ANAND PUBLIC SCHOOL

"Summer vacation is the best time for families to slow down, reconnect, and spend meaningful 'US' time together."

Dear Parents,

Summer Vacation offers a refreshing break for children - a chance to relax, explore, and rejuvenate. More than just a pause from school work, it's a precious time to nurture bonds, foster creativity and plant the seeds of values and memories that last a lifetime.

Children may not remember every toy they receive, but they will always carry the warmth of stories told, meals shared and moments spent with their loved ones. Let's use this opportunity to guide, support and connect with them in ways that matter most.

Below are few suggestions:-

1. All homework must be written clearly and neatly.
2. Assignments should be completed independently by the students. Parental support is encouraged, but the effort should reflect the child's own capabilities.
3. Try conversing in English to help them be comfortable with the language.
4. Ensure that all work is completed within the given time frame.
5. Holidays homework will be assessed and carry weight in evaluations across all subjects.
6. Children are likely to follow their routine if we give them Positive instructions and lots of praise/appreciation for what they do right.
7. Science week is celebrated in the month of July to enhance the scientific attitude.
8. Encourage daily reading. Cultivating a reading habit is key to lifelong learning.

DATESHEET FOR P.T. - 2

DATE	IV	V	VI	VII	VIII
JULY 08, 2025	English	English	English	English	English
JULY 11, 2025	Hindi	Hindi	Hindi	Hindi	Hindi
JULY 15, 2025	Science	Science	Science	Science	Science
JULY 18, 2025	S.St.	S.St.	S.St.	S.St.	S.St.
JULY 22, 2025	Maths	Maths	Maths	Maths	Maths

School will reopen on July 02, 2025 (Wednesday)

Holidays Homework will be uploaded on E-Care and our website.

Wishing you all a joyful, relaxing and enriching Summer Break

Enjoy, Enrich, Empower!

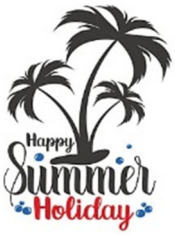

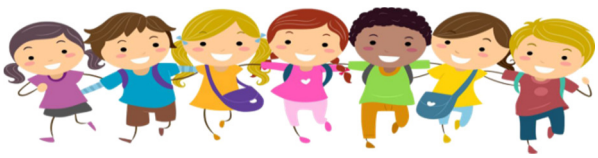

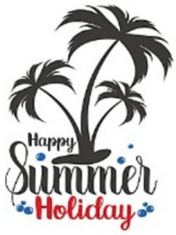

HOLIDAYS HOMEWORK FOR CLASS - VII

SESSION: (2025-26)

English

Revise P.T-2 Syllabus

Lit:- Ch. 3

Holiday H.W

- Revise P.T-2 Syllabus
- Lit:- Ch. 3 and 4
- Lang:- Adverbs, Tenses + Notice Writing
- Learn dictation words
- Do worksheets given in your Grammar Book (Pg. No:- 50, 51, 52, 53, 54, 57, 58, 59) + Do comprehension in your book Pg. No. - 177
- Write about your dream
- If you can change something about yourself what would it be?
- Write about your favourite pastime

Creative work

- Write the rules of adverbs on the A3 sheet (in flow chart)

Hindi

गतिविधि:-

1) आप अपने बड़े और बुजुर्गों की देखभाल कैसे

Holiday H.W

गतिविधि:-

1) आप अपने बड़े और बुजुर्गों की देखभाल कैसे करते हो? अपने अनुभव लिखिए

2) क्या आपने कभी किसी भीड़ भाड़ वाली ट्रेन में सफर किया है? अगर हाँ तो अपने

अनुभव बताइए

3) श्रुतलेख + पाठ (1 से 6) + PT-2 पाठ्यक्रम याद करो

P.T-2 Syllabus

- साहित्य पाठ - 4 ,5, 6
- व्याकरण पाठ - 4, 5 ,7
- विलोम - (21 - 48)
- पर्यायवाची (11 -25)
- वाक्यांश (16-30)
- अनेकार्थी (9-15)
- भिन्नार्थक (11-20)

Science

Write the following activities in a science practical file with a Labelled diagram.

1) Activity 1.1-to show that only green plants can photosynthesis (Pg. No. 9)

2) Activity 1.2-to find out if light is necessary for photosynthesis (Pg. No. 11)

3) Activity 2.1- to show the action of saliva on starch (Pg. No. 23)

4) Activity reading of temperature (Pg. No. 37)

5) Activity to obtain the crystals of copper sulphate by the process of crystallization (Pg. No. 66)

Do the practice of falling diagrams:-

1) Photosynthesis

2) Stomata on the leaf

3) Biological fixing of atmospheric nitrogen

4) Digestive system

5) Amoeba

Solve following:-

1) Picture base question of the following Pg. no. (Pg. No. 18,30,48,60)

2) Case based questions of the following Pg. no. (Pg. No.18, 31, 48, 60)

- Do the practice of assertion reason of Chapter:- 1, 2, 3, 4
- **Do revision of PT-2 syllabus**
  - Ch - 2 (Nutrition in Animals)
  - Ch - 4 (Acids, Bases and Salts)
- Do following activity on A3 sheet (any one)
  - Make a list of acidic and basic food items which one more common? Why?
  - Make a poster with an attractive slogan about not wasting food.

Social Science

Learn all the syllabus of PT-2

History:- Ch -2

Geography:- Ch -2

Civics:- Ch -2

Activities

- Make a project work on the role of government in health (1-12)
- Structure of government (13-25)
  - Central government
  - State government
  - Local government
- Component of environment (26-38)
- Map of state and capitals and union territories of India

Computer

- Revise Chapter - 1 to 3 (Full)
- Make a model of part of the computer (anyone part of the computer for example keyboard, Mouse, Monitor, Printer etc.)

Maths

Assignment

1. Write equation into statement

(i) $x+7=13$ (ii) $x-15=12$ (iii) $\frac{x}{4}=17$

2. Write statements in equation

(i) Twice a number divided by 5 is 16.

(ii) 5 times a number is 6 more than the number.

3. Is $3x+5>10$ is a equation or not?

4. Solve & check:-

(i) $8x+4=44$ (ii) $x+6.5=10.6$

(iii) $\frac{x}{5}=3.2$ (iv) $3(x+2)-2(x-1)=7$

5. The sum of three consecutive numbers is 27. Find the numbers.

6. The length of a rectangle is 2 cm more than its breadth. If the perimeter of the rectangle is 36 cm. Find its length and breadth.

7. If 5 is added to three times a number, the result is 14. Find the number.

8. The age of mother is thrice the age of her daughter. The sum of their ages is 36 years. Find their ages.

9. Find the complementary angle of (i) 52^0 (ii) 23^0

10. Find the supplementary angles of (i) 135^0 (ii) 125^0

11. Find the pair of supplementary angles

(i) 40^0, 140^0 (ii) 60^0, 30^0 (iii) 115^0, 27^0

12.

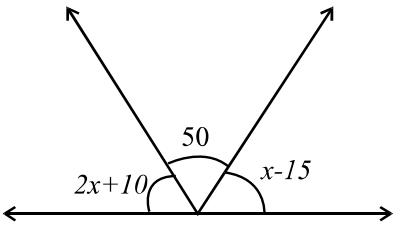

Find x

13.

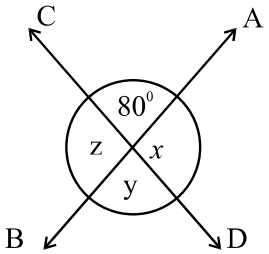

Find x, y, z

14. An angle is 50 less than its complementary angle. Find the angle and its complementary angles.

15.

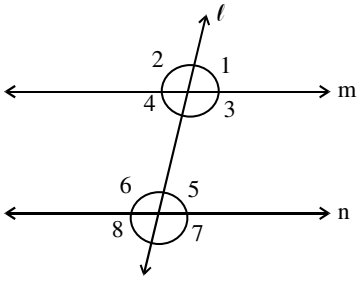

In the following figure, m||n and l is a transversal. If, find all other angles.

16.

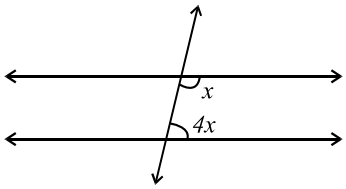

Find x, if m||n and L is a transversal.

17.

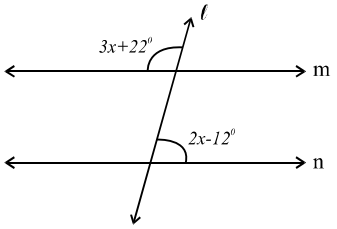

Find the value of x which makes m||n

18. The goals of two teams A and B in 5 matches are given below:-

Match	1	2	3	4	5
Goals of Team A	5	2	4	6	5
Goals of Team B	3	6	4	4	1

Draw a bar graph from the above information.

19. A coin is tossed 250 times and tail is obtain 75 times. Find probability of

(i) a head (ii) a tail

20. A die is thrown 45 times and the no. 6 is obtained 5 times. Find probability of getting no. 6

P.T-2 Syllabus of Maths

Ch. 3 (3.3, 3.4)

Ch. 4, 5 Full

Sanskrit

- गतिविधि-पाठ एक लिखो तथा अर्थ सहित श्लोक याद करो
- शब्द रूप तथा धातु रूप लिखकर याद करें
- पाठ 1 से 6 तक अभ्यास कार्य तथा अनुवाद सहित याद करो
- राष्ट्रीय प्रतीकों को अपनी उत्तर पुस्तिका में उनके नाम तथा चित्रों सहित दर्शाए।

Punjabi

1. ਸਿੱਖ ਧਰਮ ਲਈ ਕਿਹੜੇ ਗੁਰੂ ਸਾਹਿਬਾਨਾਂ ਨੇ ਕੁਰਬਾਨੀਆਂ ਦਿੱਤੀਆਂ, ਨਾਮ ਲਿਖੋ।

2. ਘਰ ਅਤੇ ਬਾਹਰ ਸਫਾਈ ਨੂੰ ਲੈ ਕੇ ਸਾਡੀ ਸਾਰਿਆਂ ਦੀ ਕੀ ਜਿੰਮੇਵਾਰੀ ਬਣਦੀ ਹੈ 15 ਵਾਕ ਲਿਖੋ।

3. ਸਮੇਂ ਦੀ ਕਦਰ ਤੇ ਇਕ ਲੇਖ ਲਿਖੋ।

4. Learn Ch. 1 - 5 (Ques./Ans. & B. Ex.)