MATHS

• Colour the boxes red which contains letters made of straight line. Colour the boxes green which contains letters made of curved lines. Colour the boxes blue which contains letters made of both straight and curved lines.

I	N	D	I	A

B	U	T	T	E	R	F	L	Y
A	F	T	E	R	N	O	O	N

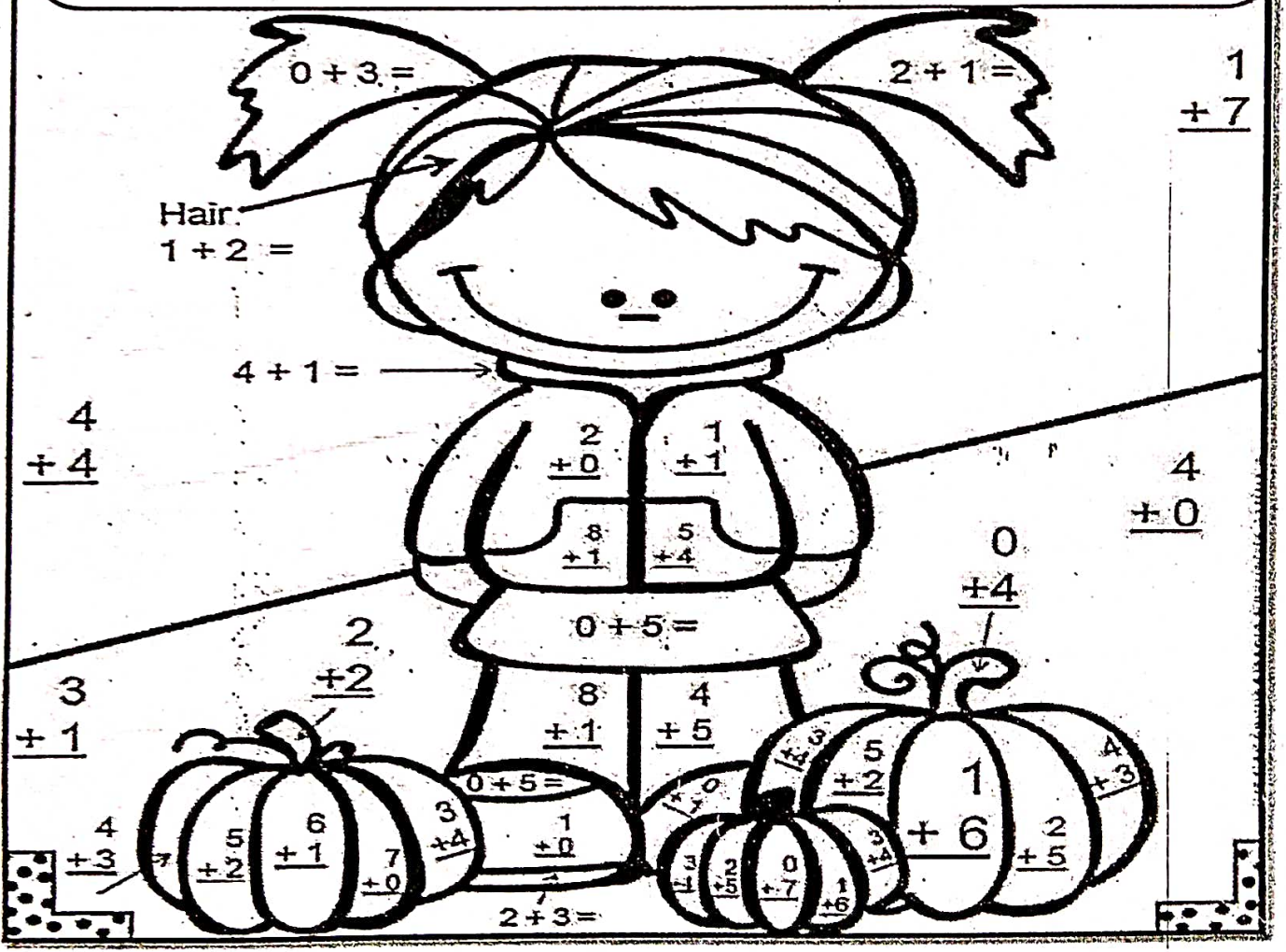

Add and colour the picture according to the code given.

Code

1 = Yellow	4 = Green	7 = Orange
2 = Red	5 = Black	8 = Light Blue
3 = Brown	6 = Light Green	9 = Blue

Write what comes:-

Before	After
____ 12	10 ____
____ 13	14 ____
____ 16	19 ____
____ 11	17 ____
____ 15	12 ____

What comes between:-

18 [ ] 20	16 [ ] 18
12 [ ] 14	10 [ ] 12
15 [ ] 17	17 [ ] 19
13 [ ] 15	14 [ ] 16

Number Bonds

Finish the number bonds for each pot of gold.

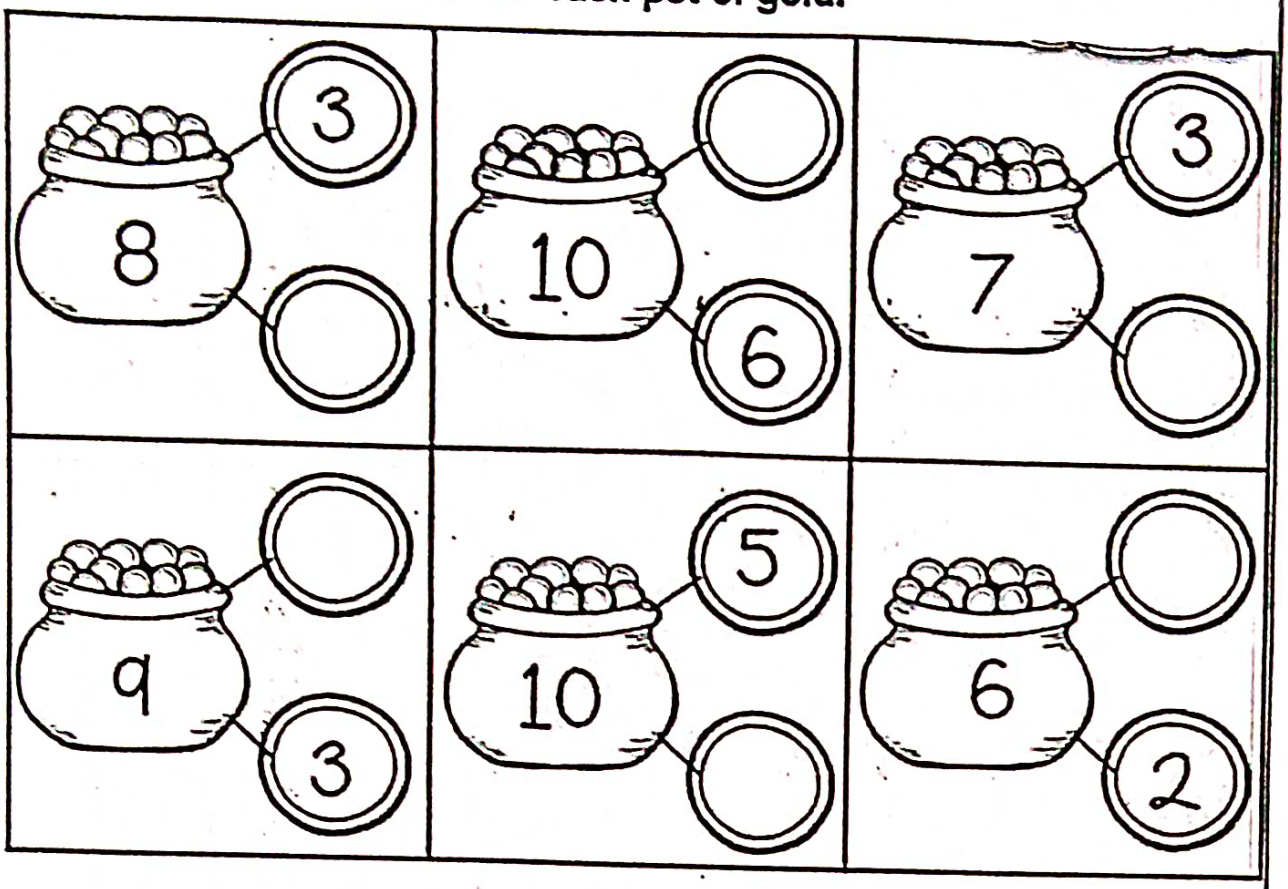

Write the number name on each cocoa cup.

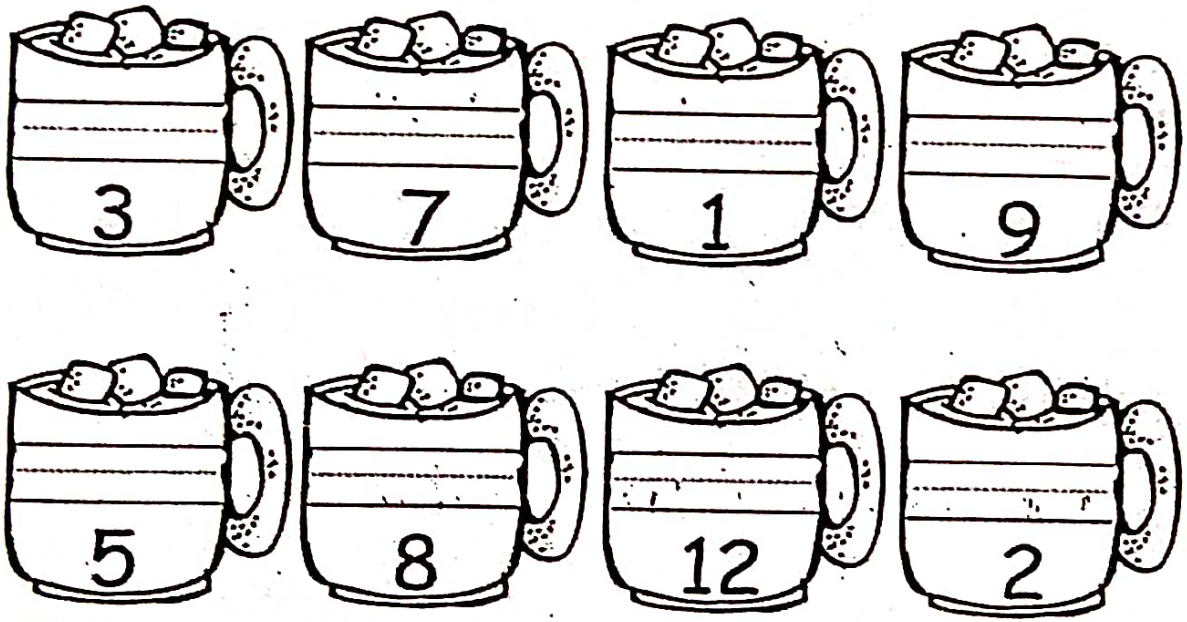

Add or Subtract. Then follow the maze with answer 6.

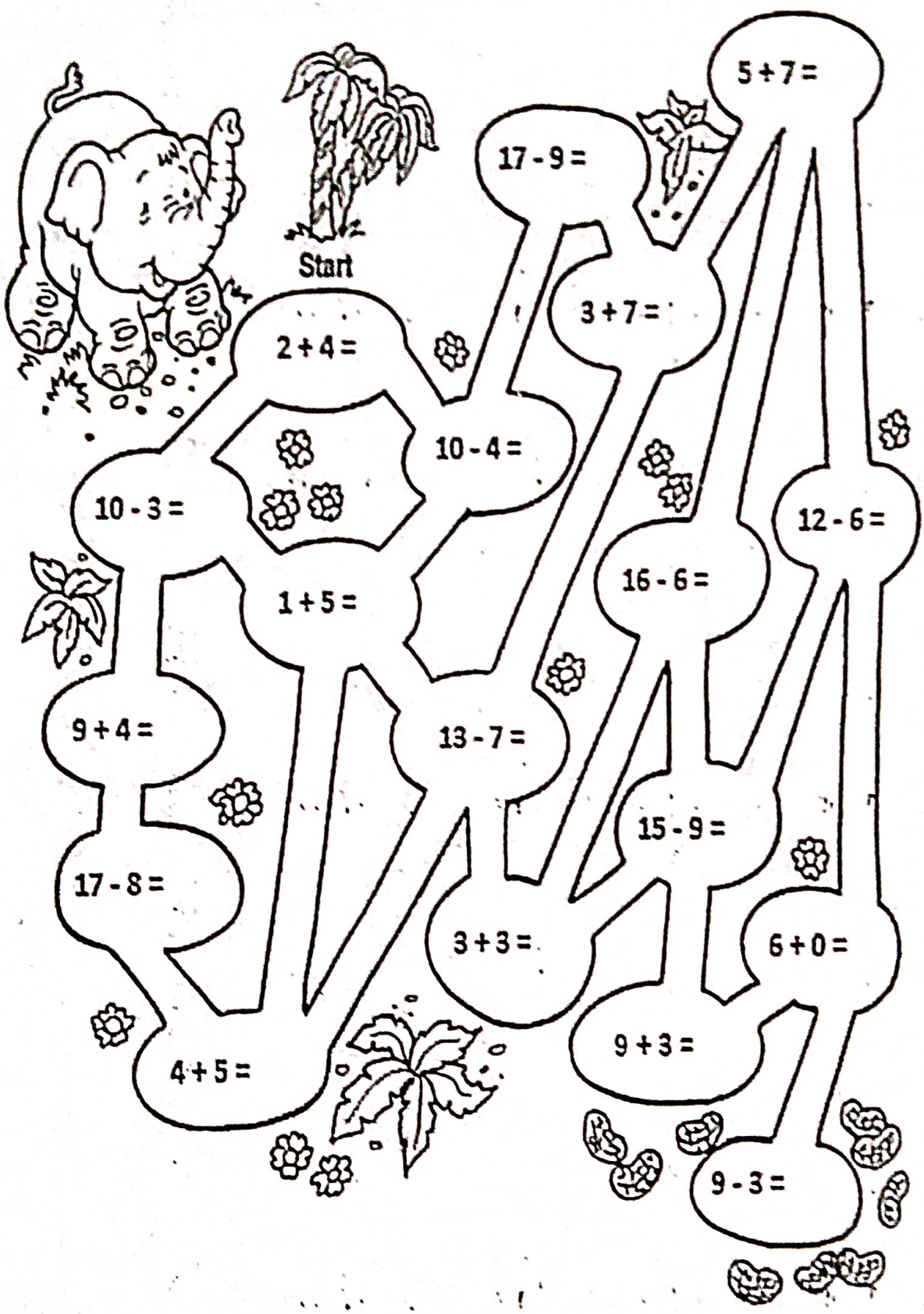

The elephant found 9 peanuts.He ate 6 peanuts. How many peanuts are left? _____

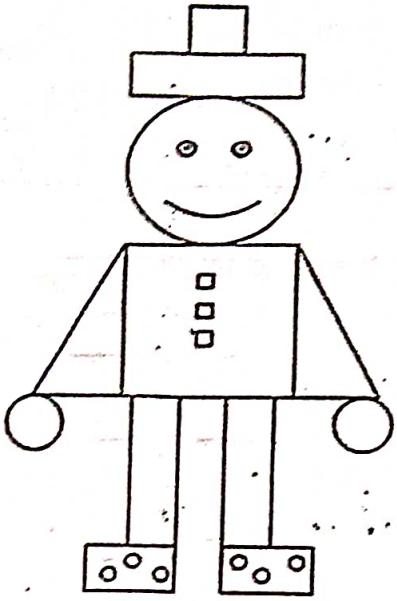

. Count and colour the shapes.

Colour

Red

Yellow

Blue

Green

Count

____

____

____

____

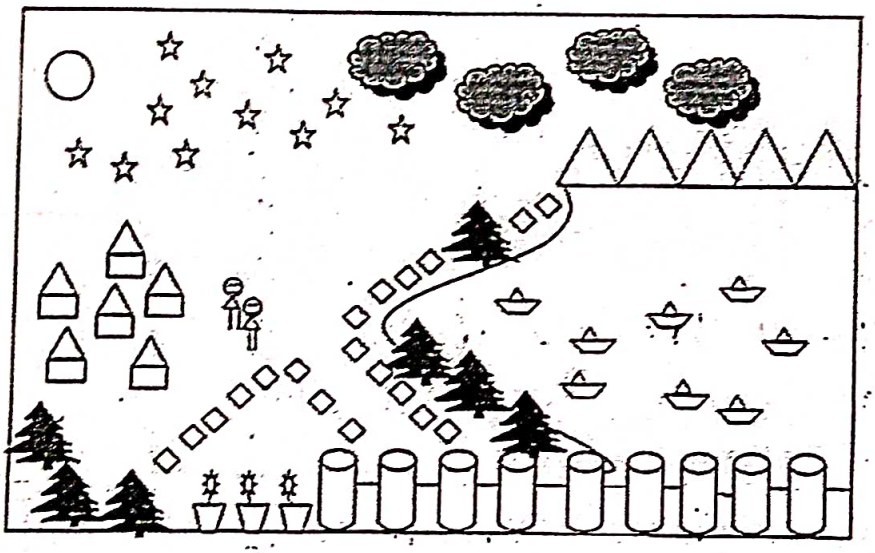

.Count each object in the picture and write its numeral and number name.

Object	Number name	Number	Object	Number name	Number
	One	1			