SUMMER VACATION

HOLIDAY HOMEWORK

GRADE – III

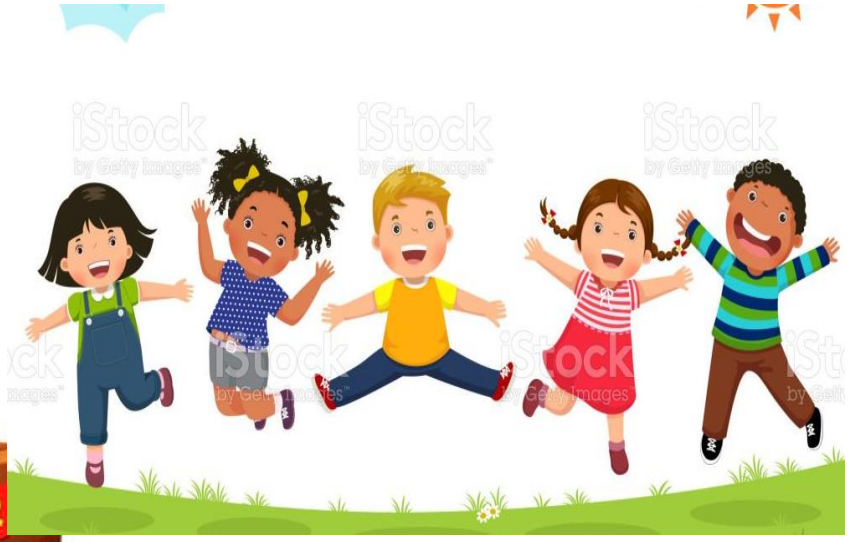

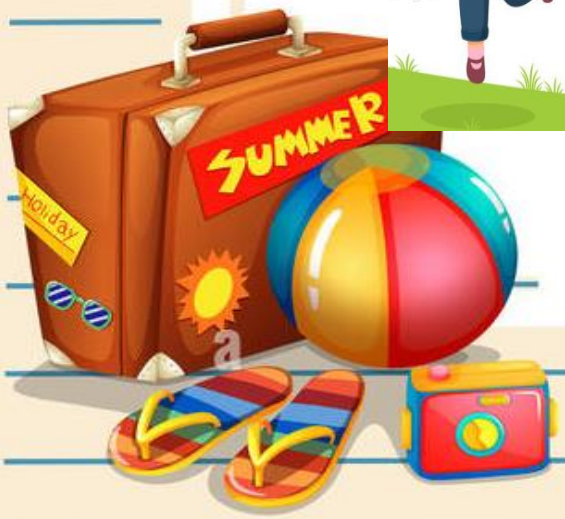

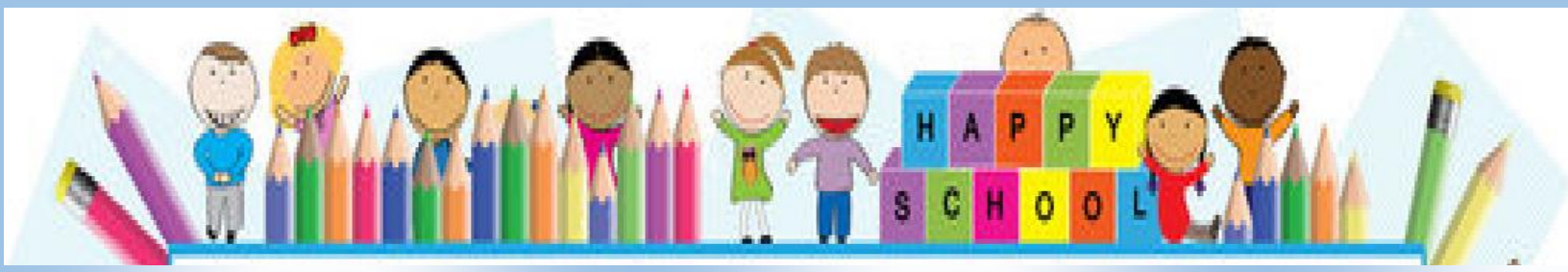

The holiday season is a perfect time to reflect on blessings, and take out ways to make life better for those around us.

Summer vacation is probably the best time of the year for you all. It's time for loads of fun though we cannot go out but getting pampered to no end and of course bonding with distant friends and cousins can be done. A time to relax as well as fruitfully occupy the children in various scholastic and co-scholastic areas. Here are a few suggestions-

* Make your child read Hindi and English story books and children's science magazine as much as possible.

* Encourage them to undertake creative writing, both in Hindi and English. You can tell them to write their experiences about vacation and maintain a daily diary. Even watching good English movies can be an enjoyable learning experience.

* To make them aware of their surroundings ,tell them to watch videos on television channels like Discovery, National Geographic, History and Animal planet.

* Do enhance creative talent, motivate them to draw, paint , prepare a PPT on any family celebration or any activity that interests them.

* Make sure that you spent quality time with your ward. Go for walks with the family. You will realize you have two God's greatest gifts…NATURE and your FAMILY. Do not forget to thank God for these gifts.

* Giving them small responsibility in household chores will make them independent.

* Teach them the importance of moral values in life. Remember the four magic words….PLEASE, THANK YOU, SORRY and EXCUSE ME. Make these a part of your personality.

* Indulge yourself in various games with them.

Our teachers have painstakingly designed interesting projects /assignments for children to be completed during the summer vacation. This would encourage in-depth learning, strengthen concepts and prepare ground for improved academic output. The key purpose of holiday homework is to inculcate 6C's in our children. It aims at encouraging creativity, character building, citizenship, communication, critical thinking and problem-solving and collaboration in the learners.

Parents can download holiday homework from school's website i.e. www.lotusvalley.edu.in or e-care pro app.

NOTICE:-

The school closes for summer vacation on May 29, 2023 and the school reopens on July 4, 2023 with the same timings.

Wish you all a fun filled, safe and healthy holidays ahead !

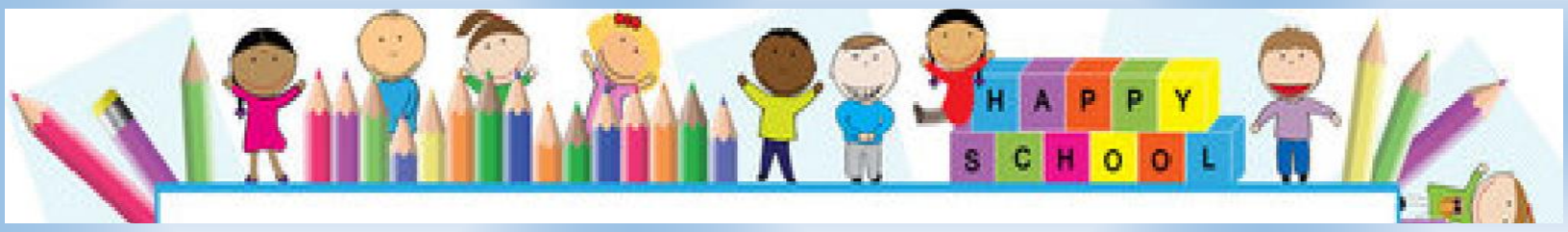

ASSIGNMENTS

Instructions for completing assignments-

- All the assignments are to be done in a separate three in one notebook (classes 1-3) and a thin register (classes 4-8)
- The written part should be neatly presented in student's handwriting. Take the help of yourparents if necessarily required.
- Remember a well presented 'Holiday Homework' fetches your marks and appreciation of yourteachers and classmates.
- Revise all the work done in class till date.

Holiday Homework
Class-III

English

A (i). Read the given poem and answer the following questions. (Roll No. 1 to 41)

Try Again

*Tis a lesson you should heed,
Try ,try ,try again;
If at first you don't succeed,
Try, try ,try again.
Once or twice though you should fail,
Try again;
If you would at least prevail,
Try again.
If we strive, "tis no disgrace
Though we may not win the race;
What should we do in that case?
Try again.
If you find your task is hard,
Try again.
All that other folks can do,
With your patience shouldn't you?
Only keep this rule in view-..
Try again.

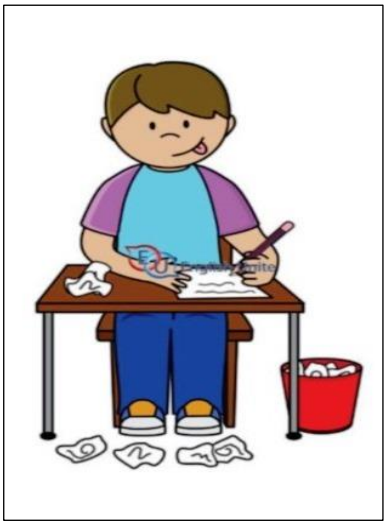

a. Pick out any two qualities from the poem that one must have to be successful.
b. What lesson is the poet trying to teach us through this poem?
c. Your friend is very upset. He shares his feelings with you. Based on what you learnt in this poem, what three things would you advise him. Write it in a paragraph.

(ii) Think of a time when you found something very challenging. It could be something as small as being able to tie your shoelaces to anything more significant as trying to read or write. Write a paragraph in about 120 words describing the challenge.
Hints:
a. What was the challenging task?
b. How did you try to overcome it?
c. How did you feel?
d. Were you successful at the end?
e. If not then what do you think you can now do to be successful?

(iii) Read chapter 1-5 from Literature Reader. Write the character sketch of your favourite character (any one) on A4 sheet. (Roll No. 1 to 41)

B. Describe a day of your meal in 50-60 words on an A4 sheet. (Roll No. 1 to 21)

C. Make a chart on "Homophones" (around 15). Beautifully decorate it. (Roll No. 22 to 41)

Maths

1. Draw 4 symmetrical shapes and their line of symmetry on an A4 sheet. (Roll No. 1 to 7)
2. Cut four 2D shapes on a cardboard and paste them on an A4 sheet. Also write their sides, vertices and give two examples each. (Roll No. 8 to 14)
3. Draw a 3D shapes on an A4 sheet and write their faces ,edges and vertices. Also, give two examples each. (Roll No. 15 to 21)
4. Write last 4 digits of your mother's and father's mobile number and estimate that to nearest 10 and 100. (Roll No. 22 to 28)
5. Write, counting from 1701 to 1750 on an A4 sheet. Color the even numbers with yellow and odd numbers with pink. (Roll no. 29 to 35)
6. Make flashcards of tables 12 to 15. (Roll no. 36 to 41)

Note - Revise chapter 1,2,3,4 and 5.
Learn tables 0 -15

Hindi

नीचे दी गई, गतिविधियों को अपने अनुक्रमांक अनुसार बनाएँ ।

1. अपने मनपसंद त्योहारों की सूचि बनाएँ और चित्र चिपकाकर या बनाकर उनके विषय मे 2- 4 पक्तियों में लिखें। (रोल नं 1 से 7)
2. स्कूल में आपकी सहायता करने वाले लोगों की सूचि बनाएँ और साथ ही यह भी बताएँ की वे किस प्रकार आपकी सहायता करते है। (रोल नं 8 से 14)
3. अपने मनपसंद पर्यटन स्थल का चित्र बनाएँ या चिपकाएँ और साथ ही चार्ट पर यह भी लिखे कि वह आपको क्यों अच्छा लगता है । (रोल नं 15 से 21)
4. सुबह की सैर से होने वाले विभिन्न फायदों के विषय में चार्ट पर लिखे | (रोल नं 22 से 28)
5. विभिन्न प्रकार के पशुओं व पक्षियों के घरों के चित्र चार्ट पर चिपकाकर उनके विषय में लिखें । (रोल नं 29 से 35)
6. यातायात के साधनों के चित्र चिपकाकर उनके नाम लिखें । (रोल नं 36 से 41)

Science

- Make a first aid box containing cotton, scissors, lotion, bandage and gauze. (Roll No. 1 to 14)
- Prepare a small chart containing picture of safely rules to be followed in school. (Roll No. 15 to 28)
- Collect pictures of a green plant, a rabbit, a fox and a lion. Arrange and paste these picture in correct order on an A3 sheet to create a food chain. (Roll No. 29 to 41)

S.St

- Make a chart on the given topic – Clean India, Green India. Decorate it beautifully. (Roll No. 1 to 14)
- How can we save petrol? Suggest some ways to save petrol?(Roll No. 15 to 28)
- You may need some help from these incase of an accident or emergency. Find out and write their addresses and phone numbers. Add more to this list. Add – fire station, Nearby hospital, police station, ambulance. (Roll No. 29 to 41)

Computer

A. Draw/paste pictures and label Input and Output Devices of a computer on A3 sheet.
B. Make a chart on uses of Operating System.

St. Vivekanand Lotus Valley Public School

Class : III-2022
Subject : English

Section -A Grammar

1.Choose the correct option

1. Identify the subject in the sentence. Everyone stayed indoors to avoid meeting other

- Indoors
- everyone
- Meeting
- others

2. Choose the correct homophone to complete the sentence.We filled up the_____in the wall with plaster.

- hole
- whole
- role
- none of the above

3. Choose the correct plural for the given noun.
fairy

- fairies
- fairys
- fairyss
- fairs

4. Choose the correct collective noun to complete the sentence.I am fortunate to have a kind and caring -_____

- Panel
- band
- Colony
- family

5. Choose the correct collective noun to complete the sentence.
Father saw a_____of ants next to the bowl of sugar.

- Colony
- band
- Fleet
- panel

- 6. Choose the correct pronouns to complete the sentences.Have you returned his pencil box to_____?

- He
- me
- Him
- we

Fill in the blanks

1. Fill in the blanks with the correct subject pronouns.
This newspaper gives us a lot of information. We should read_____every day.

2. Write the correct collective nouns from the options given.
herd wad class forest
school army bouquet troupea
_____of trees

3. Fill in the blanks with the plurals of the words in the brackets. The woman sells handmade wooden_____(comb) at the fair.

4. Fill in the blanks with correct possessive pronouns to complete these sentences.The puppy was playing with the toy. The toy is .

- 5. Fill in the blanks with correct possessive pronouns to complete these sentences.Hema said, 'Give that ball back to those boys. The ball is _____ .'

True false

1. The idiom in the sentence below is 'before the test'.I had butterflies in my stomach before the test.

True False

2. The idiom in the sentence below is 'He was as fit'.
He was as fit as a fiddle after being discharged from the hospital.

True False

3. The idiom in the sentence below is 'apple of my eye'.My sister is the apple of my eye.

True False

4. The idiom in the sentence below is 'extra mile'.
If you want to do well you will have to go the extra mile. (Max marks : 1)

True False

5. The idiom in the sentence below is 'had a field day'.We had a field day at the fair

True False

Section -B Literature

True / False -

1. The big banyan tree was next to the library

True False

2. Divya made a greeting card for Ravi

True False

3. Ravi had often travelled on his own.

True False

4. The drummer gave the drum to the boy in exchange for money.

True False

5. The man on the bridge was attacked by a pack of dogs.

True False

6. A trail shows which route one should follow.

True False

7. Ravi lived in Cuttack.

True False

8. Divya drew a black rectangle for the post office.

True False

9. The boy gave his horse away to the groom.

True False

सेंट विवेकानंद लोट्स वैली पब्लिक स्कूल

कक्षा - III

विषय - हिंदी

हिंदी

1. निम्नलिखित शब्दों की सहायता से रिक्त स्थानों की पूर्ति कीजिए:-

प्रथरीला, दूर, रामेश्वर, जिगरज़ान, खज़ाना गली

(i) नानी _____ सहेली के साथ कुछ देर बैठती है।

(ii) रानी पिटिया जयपुर से _____ पहुँची ।

(iii) स्कूल का रास्ता _____ था।

(iv) चुरिकत का स्कूल ज़्यादा _____ नहीं था।

(v) नानी ने बाज़ार की दुकान वाली गली का नाम _____ रखा हुआ था।

2. दिए गए शब्दों में से सही उत्तर चुनकर सही के सामने (✓)और गलत के सामने (X) का निशान लगाए ।

(i) सूर्य का पर्यायवाची शब्द है

सूरज ☐ आँख ☐ चाँद ☐

(ii) किसी व्यक्ति, वस्त, स्थान या भाव के नाम कहते हैं।

सज्ञा ☐ सर्वनाम ☐ विशेषण ☐

(iii) शहर में रहने वाला कहलाता है।

शहरी ☐ ग्रामीण ☐ आदिवासी ☐

(iv) हमें, नदियों या तालाबों में कंकड़-पत्थर फेंकने चाहिए।

हाँ ☐ नही ☐ दोनों ☐

(v) 'सरासर' शब्द का अर्थ है ।

बिल्कुल भी नहीं ☐ पूरी तरह से ☐ हाँ ☐

(vi) राधा टहल रही है। में संज्ञा शब्द कौन-सा है?

टहलना ☐ राधा ☐ रहना ☐

(vii) इ, उ, प्रट ए दिए गए वर्ष स्वर है या व्यजन ।

व्यजन ☐ स्वर ☐ संज्ञा

3. निम्नलिखित वाक्यों के सामने (True) और (False) का मिशान लगाएँ ।

(i) ताजमहल आगरा में है, वाक्य में संज्ञा शब्द ताजमहल' है ☐

(ii) लिंकी पाइप के अंदर नहीं जा पाया । ☐

(iii) पुस्कित की आयु 12वर्ष थी। ☐

(iv) पर' का पर्यायवाची शब्द शिला है। ☐

(v) नानी हफ्ते में दो बार घूमने जाती हैं । ☐

(vi) वेंकी चलते-चलते आगरा पहुँच गई थी । ☐

(vii) सच का विलोम शब्द झूठ होता है । ☐

(viii) वह राधा के घर गई है में सर्वनाम शब्द वह है । ☐

(ix) साथ पढ़ने वाला सहपाढी होता है । ☐

St. Vivekanand Lotus Valley Public School
Holiday Assignment
Subject: Mathematics
Class: III

Multiple choice questions:
1. Which letter is symmetric?

- S
- M
- G
- Q

2. In which of the following numbers, the place value and face value of 7 is the same?

- 7004
- 9207
- 9720
- 8173

2.

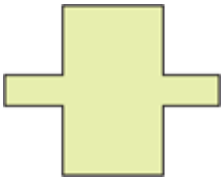

Choose the correct option.
How many lines of symmetry does this figure have?

- 3
- 2
- 4
- 1

3. Choose the option that gives the correct sequence of the following numbers inascending order: 3756, 3657, 3675, 3721

- 3756, 3657, 3675, 3721
- 3756, 3657, 3721, 3675
- 3756, 3675, 3721, 3657
- 3657, 3675, 3721, 3756

4. Choose the option that gives the correct sequence of the following numbers inascending order: 8700, 8007, 7008, 8070

- 8700, 8007, 7008, 8070
- 7008, 8007, 8070, 8700
- 8070, 8700, 8007, 7008
- 8007, 8700, 7008, 8070

Fill in the blanks

5. If 630 – 69 = 561, fill in the blank with the correct number.561

+_____= 630

6. Use >, <, or = to fill in the blank.4 × 5_____15 + 5

7.

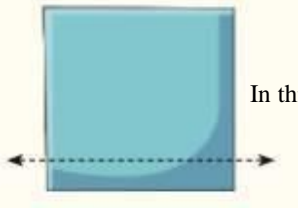

Fill in the blank with the correct answer.

In this figure, the dotted line_____(is/is not) the line of symmetry.

8.

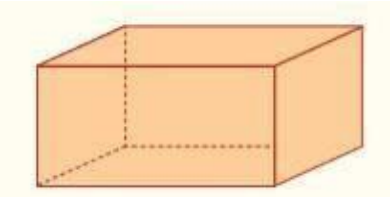

Fill in the blank with the correct answer.

has_____(8/12) corners.

9. Fill in the blank with >, < or =.
4752_____6984

State True or False

10. State true or false.
Rounding off 164 to nearest ten gives 170.

- True
- False

11. State whether the multiplication statement is true or false.4 × 8 = 56
- True
- False

12. State true or false.
The estimate of the sum of 1268 and 2631 lies between 2000 and 3000.
- True
- False

13. State true or false.
20 when multiplied 15 gives 30.
- True
- False

14.

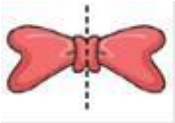

State true or false.
The dotted line is a line of symmetry.

- True
- False

Solve the following

15. Build the largest number using the digits: 5, 7, 0, 2.
16. Give the number that is 1000 less than 8773.
17. Write the following.
(a) Greatest 4-digit number
(b) Smallest 4-digit number
18. Arrange the following numbers in ascending order and in descending order: 3245, 4512, 6512, 1478

St. Vivekanand Lotus Valley Public School

Class : III

Subject : Science

Fill in the blanks

1. All living things need _____ to breathe.
2. The topmost layer of the Earth where plants grow is called _____.
3. Animals _____ by either laying eggs or giving birth to young ones.
4. The water trapped in soil is called _____.
5. The young one of a cow is called a _____.
6. Plants hold the soil together with their _____.
7. Stomata are present on the _____ of a plant.
8. All animals and plants are _____ things.
9. The topmost layer of soil is called _____.
10. Plants take in _____ and minerals from the soil.

Write True or False

1. Adding manure to the soil makes it infertile. _____
2. Plants can make their own food. _____
3. Earthworms live in the soil. _____
4. Non-living things cannot feel anything. _____
5. Soil is home to many birds. _____

Short Answer Questions

1. Name any two man-made fibres.
2. Sayema is going on a school trip to Shimla in December. What kind of clothes should she pack for the trip?
3. Name a plant which responds to touch.
4. Name three animals that live in soil.
5. Which layer of soil is the most fertile? Why?

Multiple Choice Questions

1. Which of the following things does the soil provide to plants?

- ○ Water
- ○ Nutrients
- ○ Minerals
- ○ All of these

2. Gills are found in a _____.

- ○ bird
- ○ fish
- ○ plant
- ○ lion

3. Which of these refers to the remains of dead plants and animals in the top layer of soil?

- ○ Sand
- ○ Clay
- ○ Humus
- ○ Silt

4. Which of the following grows into a tree?

- ○ Leaf
- ○ Fruit
- ○ Seed
- ○ Flower

5. Dead plants and animals get mixed with small pieces of rocks, making them _____.

- ○ polluted
- ○ eroded
- ○ fertile
- ○ all of these

St. Vivekanand Lotus Valley Public School

Class **III**
Subject **Social Studies**

Q1. Fill in Blanks

1. We go to a _____to play with our friends.
2. We should throw rubbish or garbage in _____
3. Doctors and nurses work at a _____. We go here when we are ill.
4. We go to a _____to buy fruits and vegetables. Grocery and chemist shops are also located here.
5. There are different types of swings in a_____.

Q2. Multiple Choice Questions:

1. On which of the following occasions is Kabir mostly likely to wear a kurta-pyjama?

○ Sports day ○ Eid
○ Picnic ○ Birthday

2. In which of the following regions would makki ki roti and sarso ka saag be popular?

○ Maharashtra ○ Delhi
○ Rajasthan ○ Punjab

3. Which of these is usually available in winters?

○ Mango ○ Potato
○ Watermelon ○ Guava

4. Which of these is usually available throughout the year?

○ Potato ○ Mango
○ Carrot ○ Orange

5. Which of these is usually available in summers?

○ Orange ○ Watermelon
○ Cabbage ○ Guava

Q3. Short Question and Answer:

1. Name the main directions

_____.

2. How can we find our way to a particular place nowadays?

_____.

3 How is a 'legend' useful to us?

_____.

4. How can we find the four main directions without a compass?

_____.

5. What are Landmarks?

_____.

Q4. True Or False:

1. Flippers are long flat pieces of rubber that are worn on the feet while being away from the swimming pool.

   ○True ○False

2. We should push each other in the classroom or in the playground.

   ○True ○False

3. We should keep away from a pool's drainpipes and other openings to avoid getting stuck in them.

   ○True ○False

4. We should not jump off desks and chairs.

   ○True ○False

5. We can lean out of the windows of any moving vehicle.

   ○True ○False