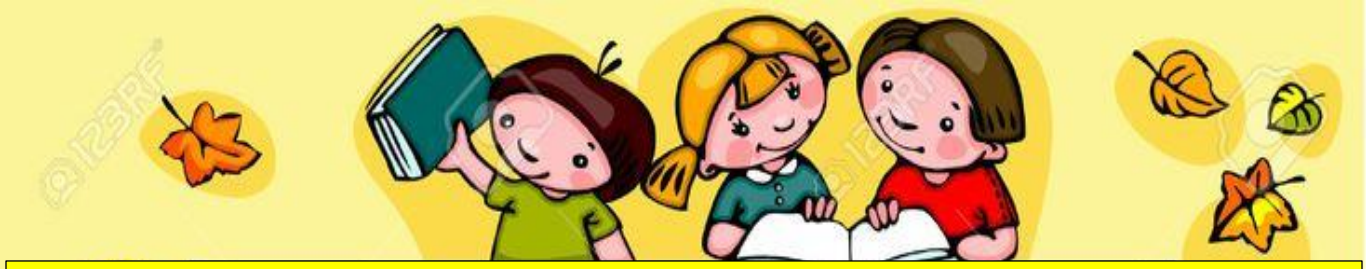

SWAMI VIVEKANAND PUBLIC SCHOOL

HOLIDAY HOMEWORK

SESSION –(2024-25)

Summer vacation is starting today……

The teachers are shouting " Hip, hip, hooray !"

Our dear principal grins from ear to ear.

And now runs down the hall shouting "Summer is here!"

The buses come early- they're usually late.

The teachers say, Hurry up! Pack up! Don't wait!

The school bell is ringing.There's no time to chat.

The whole school is emptied in one second flat.

Everone's happy.Their spirits are flying.

Except for our parents…..they're sulking and crying!

Name:……

Class: V

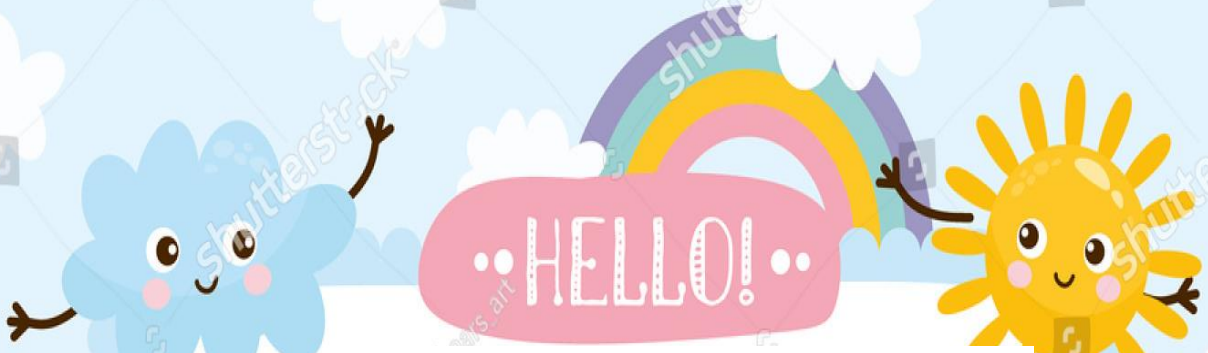

Summers Break Duration 28th May to 1st July 2024. School reopens on 2nd July.

Vacations are the most appropriate time for Kids to refresh and rejuvenate themselves, to be creative , to learn new skills and performance more enthusiastically.
Children have ample energy which should be channelized in the right direction to get the best out of them. The holidays' homework is designed, Keeping this in mind that it will build their confidence and new skills.

STAY HAPPY ,FIT AND AWESOME.

Guidelines for parents

- **Watch your child's transformation with a smile of satisfaction.**
- **Nurture your child's interest – be it art, assignment or anything else.**
- **Teach them to keep away all the technology and get with them and enjoy "OUR FAMILY TIME".As we Know "Family comes first" and a family that eats together…….smiles together.**
- **Train your child to become independent in his daily chores.**
- **Set time management to accomplish their tasks , even help your child to make the work better by opting good handwriting and making their work (projects) innovative.**
- **Inculcate the habit of reading habit to improve the vocabulary and speaking skills.**
- **Take print out of all the worksheet given in the Holidays' homework and do the work on it.**

BONDS ARE STRENGTHENED WHEN REAL INCIDENTS AND EXPERIENCES ARE SHARED AS A IMAGINARY TALE ,THIS ALSO RESULTS TO SHARE LIFE'S LESSONS. IT WILL REALLY HELP TO BUILD THEIR CONFIDENCE

Mathematics

- Do Interactivity of Chapter-1 to 3 from Oxford advantage app
- Revise chapter -1 to 3
- Solve the worksheet given below in separate holiday notebook

  Activity :
- **Make a working model of 2D and 3D shapes**

  (Roll no - 1 to 14)
- **Make a spinning wheel of multiplication.**

  (Roll no - 15 to 28)
- Make a working model of place value TLM

  (Roll no - 29 to 41)

Mental Maths

- **Solve the puzzle :-**

  a)

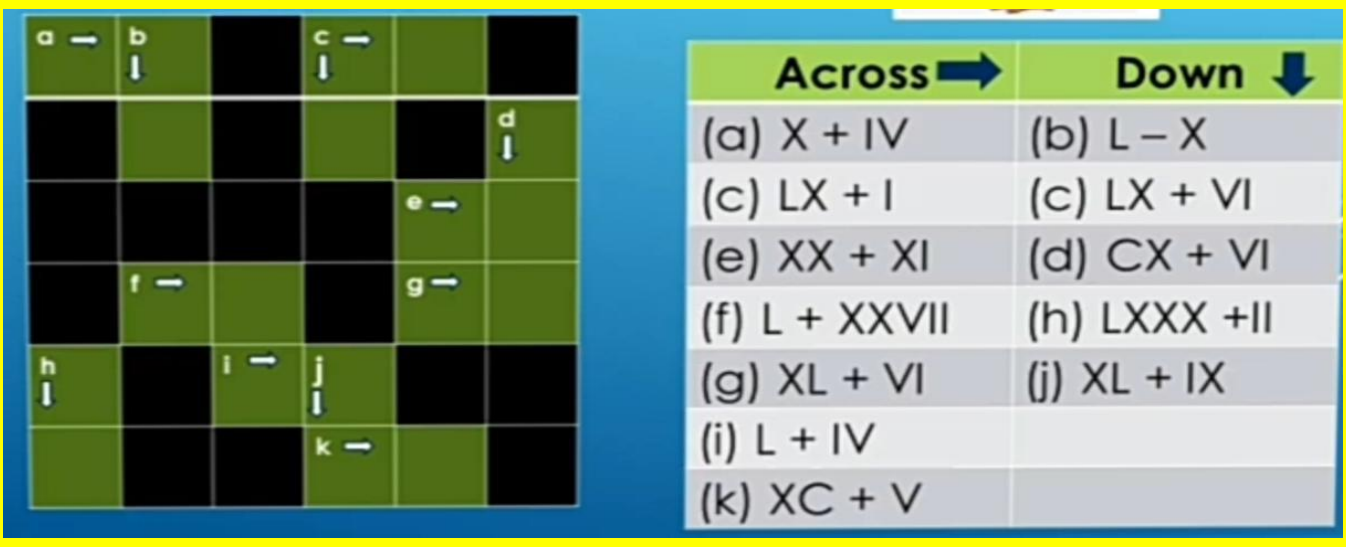

Complete the cross number using Hindu - Arabic numerals :-

Across ➡	Down ⬇
(a) X + IV	(b) L – X
(c) LX + I	(c) LX + VI
(e) XX + XI	(d) CX + VI
(f) L + XXVII	(h) LXXX +II
(g) XL + VI	(j) XL + IX
(i) L + IV	
(k) XC + V	

b)

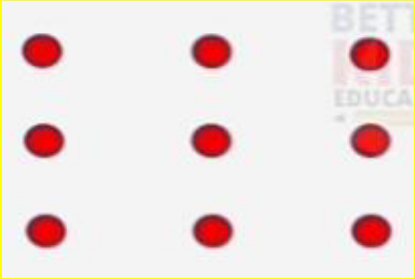

Can you join 9 dots with four straight lines without taking your pencil off the paper. You can not go over any line.

Worksheet

Q.1) Write tables from 2 to 20

Q.2) Write the number name using Indian and International system of numeration by inserting commas :

- 956527158
- 2099006
- 67364712

Q.3) Solve the followings :

- 6352983 + 580963
- Subtract 6532095 from 90865432
- 20935 x 524
- 56536 ☐ 65

Q.4) Identify the pattern and fill in the blanks :

a) 1,3,6,10,15,___,___,___,___

b) 1,4,9,16,25,___,___,___,___

Q.5) Find the average of the given numbers :-

a) 7,11,13,9,15

b) The first 10 odd numbers

c) The first seven multiples of 8. Is the average a multiple of 8 ?

Q. 6) Write the following in Roman numerals :-

- 476
- 579
- 1038
- 212

Q. 7) Write the following in Hindu -Arabic numerals :

- CXXXV
- DXII
- MDXXV
- LXIX

Q. 8)

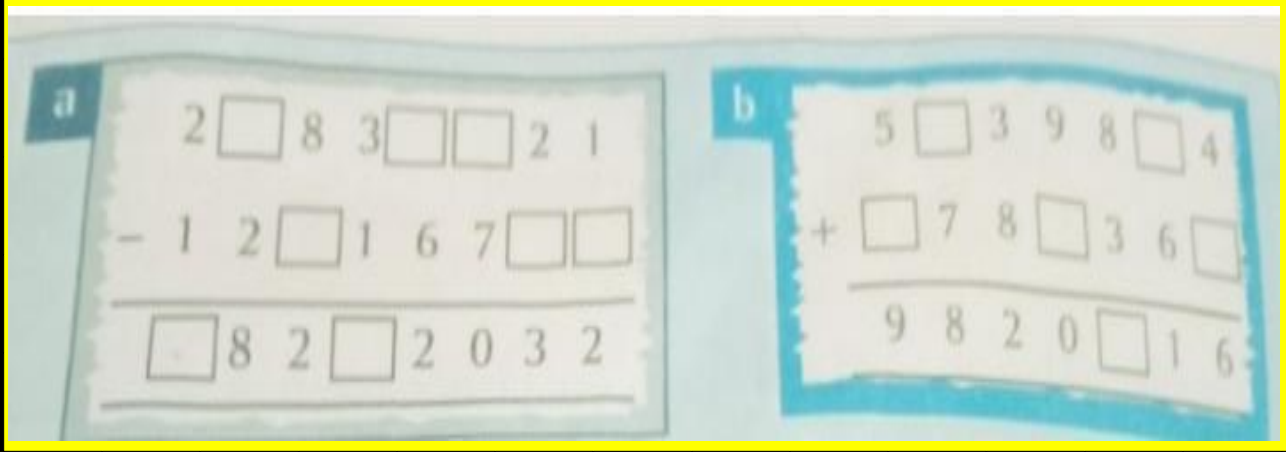

Fill in the boxes using correct digits :

Q.9) **Word Problem :**

- Divide the largest 8-digit number by the largest 3-digit number and find the quotient and remainder?
- Raju sales chairs. if he sells each chair for Rs 432 at a profit of rupees 51, what is the cost price of the chair ?
- The product of two numbers is 2,69,928. If one number is 552. Find the other number?
- The difference of two numbers is 2,40,33,152 .If the greater number is 7,25,55,086 . Find the smaller number.
- Aman bought a table for ₹1725. He sold it at a loss of ₹358. What was the selling price of the table ?

Q. 10)

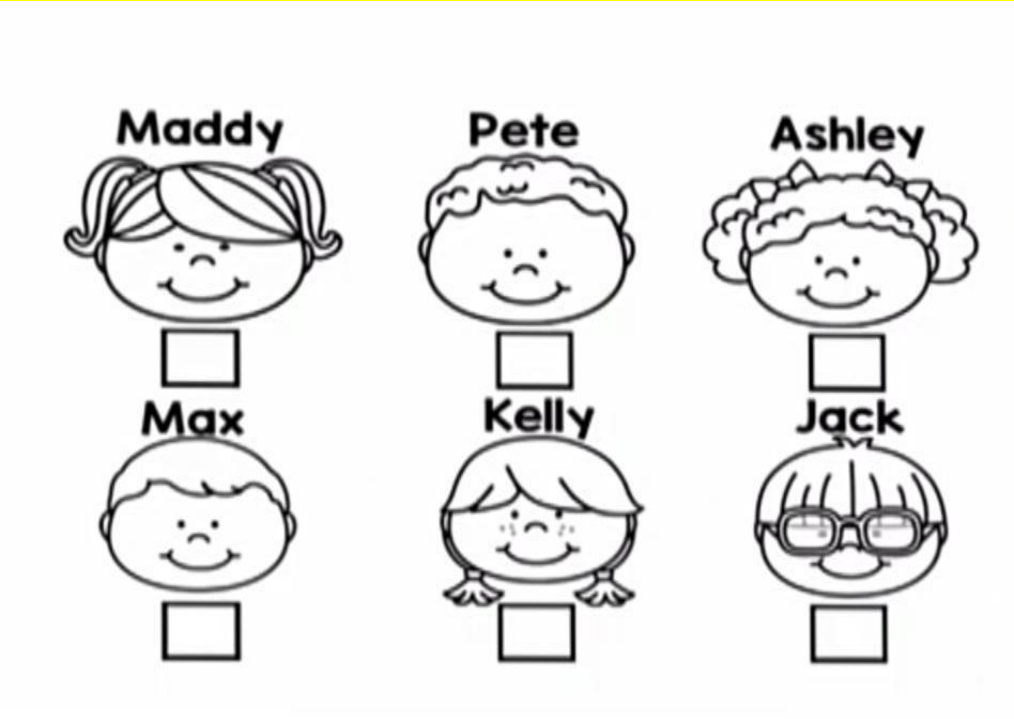

Case Study :

Read the description of the kids to find out their ages. Write the kids ages below :

a) Kelly is 3 years older than Pete.
b) Jack is the same as age as Ashley.
c) Max is 2 years older than Kelly
d) Pete is 9 years old
e) Ashley is 3 years younger than Max and 2 years older than Maddy.

English

1)Read the literature Reader stories to increase your reading skills.

2)Write the summary of two stories making it interesting using your own vocabulary and sentences. (You can write on coloured sheets and paste the same in fair notebook.

3)Make a presentation on A4 size sheet and put it in an attractive hand made folder: The topics are:

a) Thanks giving nots for your B'day present to your friend.
b) Read the English News paper headlines and make the list of twenty (20) current affair topics.

4)Do the pages marked in COMPACTA.

5)Take earthern pot decorate it showing your art calibre,pot two plants water it regularly as required and keep it in Sun also.Bring in school when shall be asked

6)Prepare the speech on anyone topic

Roll no. (1-12) Festivals

(13-24) Elections

(25-36)Benefits of yoga

(37-41)Importance of reading

Social Studies

Learn chapter 2, 3 full from notebook and book.

Write and learn assignment of chapter 2 ,3 in fair notebook .

Do the following according to the roll numbers(Roll no. 1 – 10)

Make a model of globe using a plastic ball and needle like stick.(Roll no 11 - 20)

Make a working model of the rotation of earth by showing day and night .(Roll no 21 – 30)

Pre pare a collage of the types of deserts.(Roll no 31 -38)

Make a model of the electronic voting machine on a hardboard sheet .

Chapter 2

Fill in the blanks

1. temperature _____with increasing hight or altitude .
2. Mount _____ in Africa is situated near the equator .
3. The amount of _____ present in the air is called humidity.
4. The temperate zone lies between _____ and _____.

State 'true' and 'false'.

1. land and sea breezes keep the coastal region hot .
2. There are 5 heat zones .
3. Hot and dry winds called loo .
4. The torrid zone is cool and pleasant .
5. The torrid zone lies between the north pole and South pole.

Chapter 3

Fill in the blanks

1. Canopy is the _____. layer of the forest .
2. _____ is a place which receives scanty or no rainfall .
3. Amazon rainforest is _____ of the earth.
4. In desert , day time temperature is_____ and night time temperature is _____.
5. People who lived and hunt in Kalahari desert are called _____.

State 'true' or 'false'.

1. There are 8 layers of evergreen forest .
2. The hot desert are found between 10 degree north and 10 degree South .
3. Camel is called as _____ of the desert.
4. Antilops ,scorpions, lizard found in desert .
5. Gobi desert is a hot desert.

Science

Must do:- ✓ Eat healthy food and drink lots of water & juice.

✓ Read every day. Watch less of T.V.

✓ Revise and practice all the work done in the class.

Note - Do the worksheet given below in separate notebook.

- Read chapter 1,2, 3 carefully.
- Learn notebook and student book work of chapter 1,2,3.
- Do science worksheets.
- Do interactivity related to chapter 1,2,3 in Oxford advantage app.
- Write words to know section in holidays homework notebook.

Make a model:-

1. Solar system (Roll no.1-10)
   https://youtube.com/shorts/iM7Oa2BnZrY?si=5vIE3CnJiOsP6T48
2. Pulley (Roll no.11-20)
   https://youtu.be/-XoFzUz-QfI?si=0GOHzah-7tXS7A4u
3. Volcano eruption (Roll no.21-30)
   https://youtube.com/shorts/Xc6wPmus21s?si=WiStty38rDyljKOT
4. Solar power irrigation(Roll no. 31-41)
   https://youtube.com/shorts/uEeJ1HPa-GE?si=f63LKyyv7ylY6pGg

Worksheet

1. **Fill in the blanks:-**

1. _____ is the male part of a flower that contains the pollen grains.
2. When a liquid is heated _____are formed on the surface.
3. Aur tadpole breathes with the help of _____.
4. Animals are group animals basis of presence or absence of _____.
5. The animals that give birth to young babies are called ____.
6. The process by which water changes into vapour is called _____.
7. The _____ stores urine.
8. A butterfly egg hatches into a _____.

2. True or false -

1. The albumen is rich in protein.
2. Most important part of fruit is the seed because it contains the baby plant inside it.
3. The particles in a substance move faster when heated and slower when cooled.
4. Petals are mostly green in colour.
5. Living things can produce more of their kinds.
6. An insect body is usually divided into head ,body and tail.

3. Multiple choice questions

1. Which of the following animals undergoes metamorphosis

a.. frog. b.giraffe c. Zebra. d. monkey

2. Which of the body parts does not belong to insect?

a .Abdomen. b. thorax c. gills. d. head

3. Animals present around us are sometimes group based on their _____

a. Hair colour. b skin texture c. eyes. d. Backbone

4. How many states of matter are there?

a. One. b. Two c. Three. d. Four

5. Which of the following is not a method of seed dispersal?

a. Water. b. Wind c. insects. d. Mail

Safety and First aid

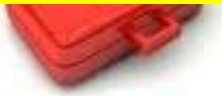

1.

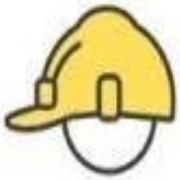

Fill in the blanks using the words given in the box

zebra crossing calamine seat belt antiseptic lotion

a. Always wear a _____ while travelling in a car.

b. _____ should be applied in case of burn.

c. In case of insect bite, apply _____ lotion on the skin to soothe it.

d. We should use _____ to cross the road.

2. Complete the following sentences.

a. Burns should be _____

b. Wear dry rubber slippers while _____

c. Always play in a _____

d. First aid is given when _____

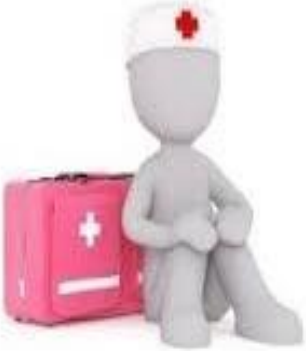

3. Define

a. First aid

b. Antiseptic

4. Choose the correct word.

a. Always wear (silk / cotton) clothes while working in the kitchen.

b. Do not open the door for (relatives / strangers).

A. Choose the correct answer.

1. Rocks are found in which of the following.
a. hills b. mountains c. rivers d. all of these
2. Which of the following is used for making statues.
a. Marbles b. sandstone c. talc d. chalk
3. The following rock is used to make kitchen counters
a. slate b. granite c.sandstone d. marble
4. which of the following mineral is used to make mirrors and glasses.
a. china clay b. tungsten c. silica sand d. talc

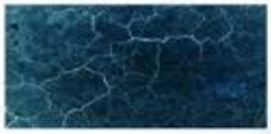

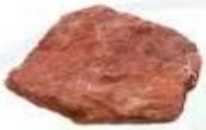

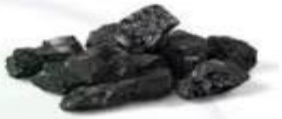

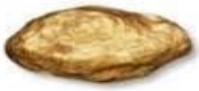

B. Identify the following.

_____ _____ _____ _____

Changes Around Us

FILL IN THE BLANKS

1. The changes that can be reversed are called _____ changes.
2. The changes that cannot be reversed are called _____ changes.
3. On heating , the metals _____
4. On cooling , the metals _____
5. Burning of incense stick is an _____ change.
6 On heating metal rim _____ and fits into the wooden wheel.

CHOOSE THE CORRECT ANSWER

1 Ripening of fruit is a (reversible / irreversible) change.
2 In (reversible / irreversible) change we cannot get back the original components.

TRUE OR FALSE

1. Growing of trees is an irreversible change. _____
2 Formation of curd from milk is a reversible change ._____

NAME THE FOLLOWING

1 Name any two reversible changes .
2 Name any two irreversible changes.

DISTINGUISH BETWEEN

Reversible and Irreversible changes

CLASSIFY THE FOLLOWING CHANGES INTO REVERSIBLE AND IRREVERSIBLE CHANGES

1 Crumpling of paper
2 Burning of paper
3 Sawing of wood
4Cooking of food
5 Change of water into water vapour
6 Ironing of clothes

Hindi

खंड क(व्याकरण)

प्रश्न 1 निम्नलिखित वाक्यों में रिक्त स्थानों की पूर्ति कीजिए -

- वर्णों के दो प्रकार —-- तथा —--हैं ।
- व्यंजनों के उच्चारण में —--की सहायता ली जाती है।
- क्ष,त्र,ज्ञ,तथा श्र —-- व्यंजन है ।
- एक से अधिक वर्णों के सार्थक समूह को —--कहते हैं ।
- अग्नि का तद्भव शब्द —-- है ।

प्रश्न 2 निम्नलिखित शब्दों का वर्ण विच्छेद कीजिए-

प्रभात, कामयाबी, नाकाम, अजायबघर, आलोक

प्रश्न 3 निम्नलिखित अशुद्ध शब्दों को शुद्ध करके लिखिए-

रौशनी, पोधा, रितु , अवश्यक ,सप्ताहिक

प्रश्न 4 निम्नलिखित शब्दों के तद्भव शब्द लिखिए-

मयूर, अग्नि ,पंच ,दुग्ध, रात्रि

प्रश्न 5 निम्नलिखित निम्न शब्दों के विलोम शब्द लिखिए-

आकाश, आदर ,एकता, प्रिय, उदास, प्रशंसा

प्रश्न 6अनेक शब्दों का एक शब्द लिखिए-

- जानने की इच्छा रखने वाला
- साथ पढ़ने वाला
- जो सब कुछ जानता हो
- साथ काम करने वाला
- जिसकी तुलना न की जा सके

प्रश्न 7 ई ,दार,लु प्रत्यय से तीन-तीन शब्द बनाइए-

प्रश्न 8 व्यक्तिवाचक ,जातिवाचक संज्ञा के पांच- पांच शब्द लिखिए -

प्रश्न 9- परिभाषाएं लिखिए -

भाषा, स्वर, व्यंजन ,बोली ,व्याकरण

प्रश्न 10 निम्नलिखित शब्दों की भाव वाचक संज्ञा लिखिए-

बच्चा, लड़का, बूढ़ा, खट्टा ,मीठा

खंड ख (साहित्य)

- पाठ(2 से 4)तक की पूर्ण रूप से दोहराई कीजिए अभ्यास कार्य सहित
- खंड ग(लेखन कार्य)
- निम्न कार्य व्याकरण की कार्य पुस्तिका में कीजिए।
- निम्नलिखित विषय पर निबंध लिखिए **"विद्यालय का वार्षिकोत्सव"**
- आदर्श विद्यार्थी
- पत्र- किसी पर्यटन स्थल की यात्रा का विवरण करते हुए मित्र को पत्र लिखिए
- पुस्तकालय में हिंदी की पुस्तक मंगवाने के लिए पुस्तकालय अधिकारी को पत्र लिखिए।

(रचनात्मक कार्य)

- ईमानदारी व सच्ची निष्ठा का संदेश देने वाली कहानी ए3 शीट पर लिखिए (रोल नंबर 1 से 20 तक)
- भारतीय संविधान द्वारा मान्यता प्राप्त भारतीय भाषाओं की सूची तैयार कीजिए ए3 शीट पर (रोल नंबर 21 से 33 तक)

Art & Craft :-

- Make a Doll wall hanging.(Roll No 1 to 15)
- Make a Wall hanging Rajasthani Decoration from cardboard.(Roll no 15 to onwards)

Computer :-

- Make a 3-D chart on "Generation of Computers"(Roll No 1 to 12)
- Make a 3-D chart on " Microsoft Shortcut Keys "(Roll No 13 to 22)
- Make a Chart on " Digital media" (Roll no 23 onwards)