St. Vivekanand Lotus Valley Public School

Class – VIII
Session – 2023-24

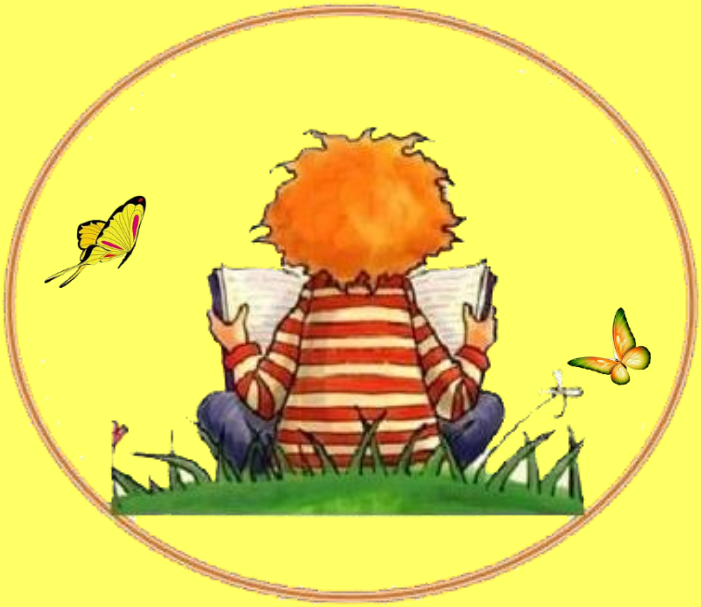

Summer Holidays Homework & Assignment

English

Module one (BBC)

Do Practice of Unseen Passages Reading section Pg no 04 to 25 & Pg no 43 to 53

Module Two (BBC)

Do Practice of Notice	Pg no 69 to 79
Diary Entry	Pg no 88 to 92
Descriptive Paragraph	Pg 96 to 102
Conjunctions	Pg no. 361 to 366

Revise all the Writing Section Which is done in Lang NB & Grammar Topics Which is done in BBC

Literature (Revise all Chapters & Poems Thoroughly)

1. The Portrait of a Lady
2. A Tiger in The House
3. Up From Slavery

Poems

1. Somebody's Mother
2. The Tiger in the Zoo
3. Caged Bird

1. The students are directed to read English newspaper and magazines daily and update themselves with the current affairs.
2. Maintain a personal diary and right two new words everyday along with current affairs.

Creative writing

1. On A-4 sheet write 6 suggestions about caring for working animals
2. Collect five advertisements of Indian brands from newspaper / magazines and paste in your grammar notebook
3. Prepare tenses chart according to roll number
   - Present Tense (1-15)
   - Past Tense and (16-30)
   - Future Tense (31-45)

Hindi

Hindi lit:- learn all the work done in book and notebook

Hindi language:- learn all the work done in N.book and do(संज्ञा व सर्वनाम के भेद)
(पत्र:-page 343-4-5, page344-6,345-7)

* नगर विकास प्राधिकरण के सचिव को पत्र लिखकर अनुरोध कीजिए कि आपके चंदनपुर मोहल्ले की सड़कों में अनगिनत गड्ढे हैं बरसात आने से पहले उन सड़कों की दशा में आवश्यक सुधार किया जाए।

* वाहन खड़े करने की भूमिगत व्यवस्था की मांग करते हुए दैनिक समाचार पत्र' हिंदुस्तान 'के संपादक को एक पत्र लिखिए।

अनुच्छेद (page-360-4)

सवाद-लेखन—1)देश मे बढ़ते हुए भ्रष्टाचार के संबंध में दो पड़ोसियों में हुई बातचीत को संवाद के रूप में लिखिए।

2) परीक्षा में आए कठिन प्रश्नों को लेकर दो सखियों में बातचीत को संवाद के रूप में लिखिए।

3) परीक्षा की तैयारी के संबंध में दो विद्यार्थियों के बीच हुई बातचीत को संवाद के रूप में लिखिए।

अपठित गद्यांश:--(page no.--313-1,2,page no.:--314—2,page–315–3,page—316–4,page–317–5)

Project work:----Roll no.1 to 20. चार्ट पर चित्र सहित कविता का वर्णन कीजिए।

Roll no. 21 to 42. चार्ट पर चित्र सहित कहानी लेखन कीजिए।

*' जैसा करोगे वैसा भरोगे ']विषय पर लघु कथा लिखिए

*' बचपन की स्मरणीय घटना' विषय पर लघु कथा लिखिए

Maths

1. Rational Numbers

Q 1 Find the reciprocal of -2.

Mark (1)

Q 2 The sum of two numbers is $\frac{5}{9}$. If one of the numbers is $\frac{1}{3}$, find the other.

Mark (1)

Q 3 Write the additive inverse of $\frac{2}{3}$ and show that their sum is zero.

Mark (1)

Q 4 Simplify $\frac{7}{6} \times \frac{-3}{28}$ and find its reciprocal.

Mark (1)

Q 5 The product of two rational numbers is 15. If one of the numbers is –10, find the other.

Mark (1)

Q 6 Write any three rational numbers between –5 and 0.

Mark (1)

Q 7 True of False: 1 is the only rational number that is equal to its reciprocal.

Mark (1)

Q 8 Simplify: $\frac{-4}{13} - \frac{-3}{26}$

Marks (2)

Q 9 Verify $\frac{-2}{5} + \left[\frac{3}{5} + \frac{1}{2}\right] = \left[\frac{-2}{5} + \frac{3}{5}\right] + \frac{1}{2}$.

Marks (2)

Q 10 Verify: $\frac{1}{2} \div \left[\frac{-1}{3} \div \frac{2}{5}\right] \neq \left[\frac{1}{2} \div \frac{-1}{3}\right] \div \frac{2}{5}$.

Marks (2)

3. Understanding Quadrilaterals

Q 1 Name the regular polygon with 8 sides.

Mark (1)

Q 2

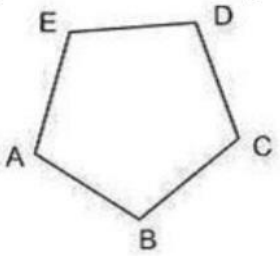

Find the number of diagonals in the figure given below.

Mark (1)

Q 3

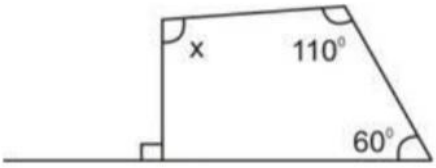

Find x in the following figure.

Mark (1)

Q 4 Find the measure of each exterior angle of a regular polygon of 9 sides.

Mark (1)

Q 5 Name the quadrilateral whose diagonals are perpendicular bisector of each other.

Mark (1)

Q 6 Name a quadrilateral with exactly one pair of parallel sides.

Mark (1)

Q 7

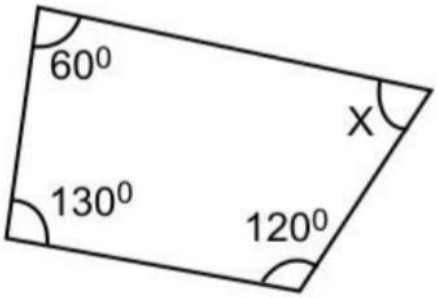

Find x in the following figure.

Marks (2)

2. Linear Equations in One Variable

Q 1 Solve the equation: $\frac{1}{x}+\frac{2}{x}=3$.

Mark (1)

Q 2 The two third of a number increased by 9 equals 19. Find the number.

Mark (1)

Q 3 Solve the equation: $\frac{6}{2x-(3-4x)}=\frac{2}{3}$

Mark (1)

Q 4 Solve the equation: $\frac{2x}{3x+1}=-3.$

Mark (1)

Q 5 Solve the equation: 5x - 3 = 3x - 5

Mark (1)

Q 6 Solve the equation: $\frac{5x-7}{3x}=2$

Mark (1)

Q 7 Solve the equation: $\frac{x}{5}+1=\frac{1}{15}$

Marks (2)

Q 8 Solve the equation: $x-2x+2-\frac{16}{2}x=3-\frac{7}{2}x$

Marks (2)

Q 9 Solve the equation: $\frac{x^2+4}{3x^2+7}=\frac{1}{2}$

Marks (2)

B) Art and Integration (use your creativity or take help from internet)

1) Draw an activity on Rational Numbers on A4 sheet.
2) Draw an activity on linear equation in one variable on A4 sheet.
3) Draw an activity on understanding the quadrilaterals
4) Draw an activity on square and square root.

C) Revise Ch-1,2,3,4(Rationall numbers , linear equation in one variable, understanding the quadrilateral data handling)

Science

1) Draw all diagrams neat & clean in your scrap notebook . Please do not use same side of page for next diagram. This work is based on your creativity.
   - To draw the flow chart of Nitrogen Cycle .
   - To draw the diagram of types of microorganisms
   - To draw the pictures of metals and non metals .
   - To draw the diagram of Green house effect .
   - To draw the diagram of the candle flame.
2) **Revise these Chapters** (Crop production, Microorganisms, Metals & Non metals, Combustion & flame) thoroughly.

Social Science

Revise

History : Ch- 2 (Expansion of British Power)
Ch- 4 (Tribal Communities)

Geography : Ch- 4 (Minerals & Resources Power)

Civics : Ch- 3 (The Parliamentry System

Activity :

Do a Research on "Education that India needs"

&

View upon "Each one Teach one".

Activity :

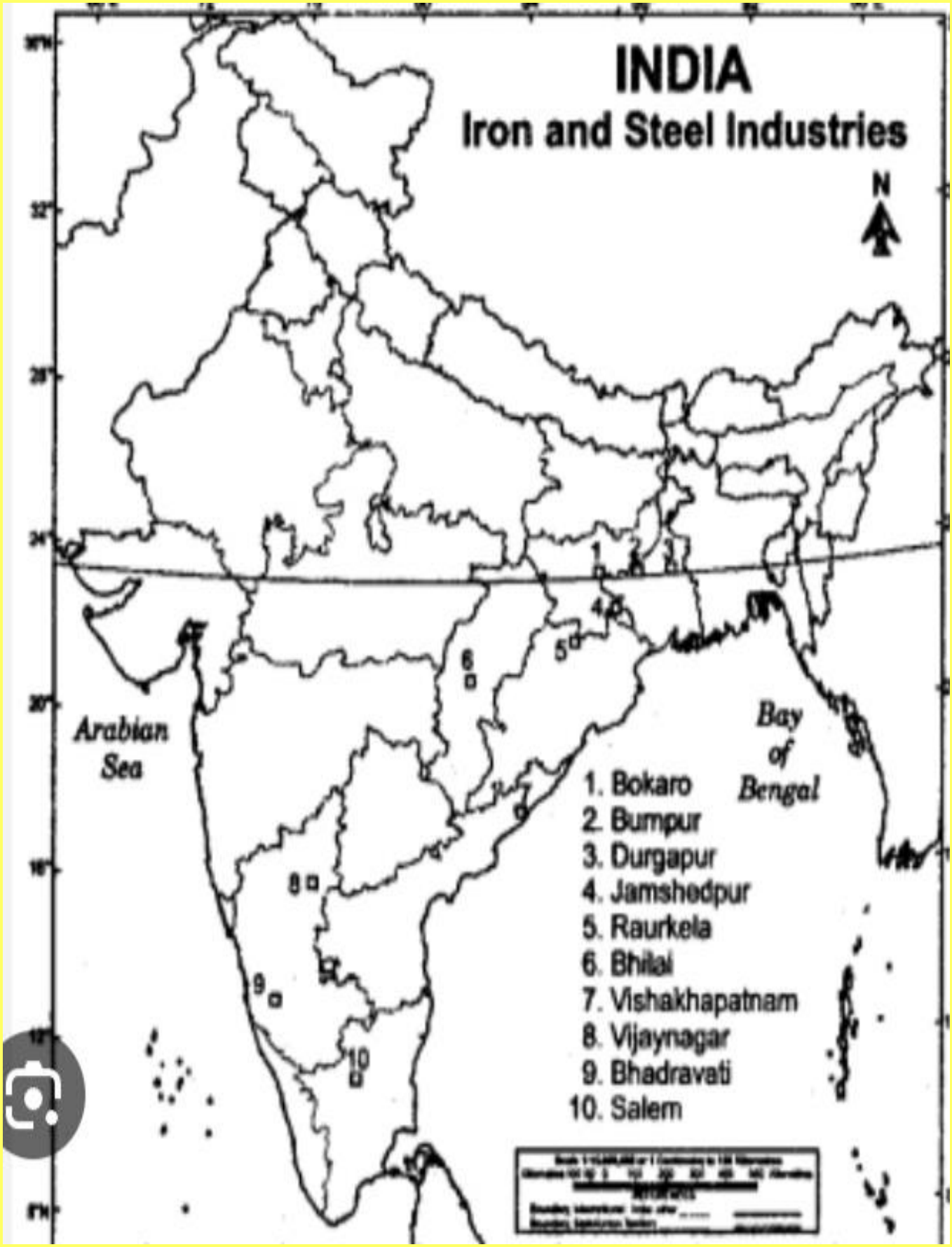
INDIA
Iron and Steel Industries
N
Arabian Sea
Bay of Bengal
1. Bokaro
2. Burnpur
3. Durgapur
4. Jamshedpur
5. Raurkela
6. Bhilai
7. Vishakhapatnam
8. Vijaynagar
9. Bhadravati
10. Salem

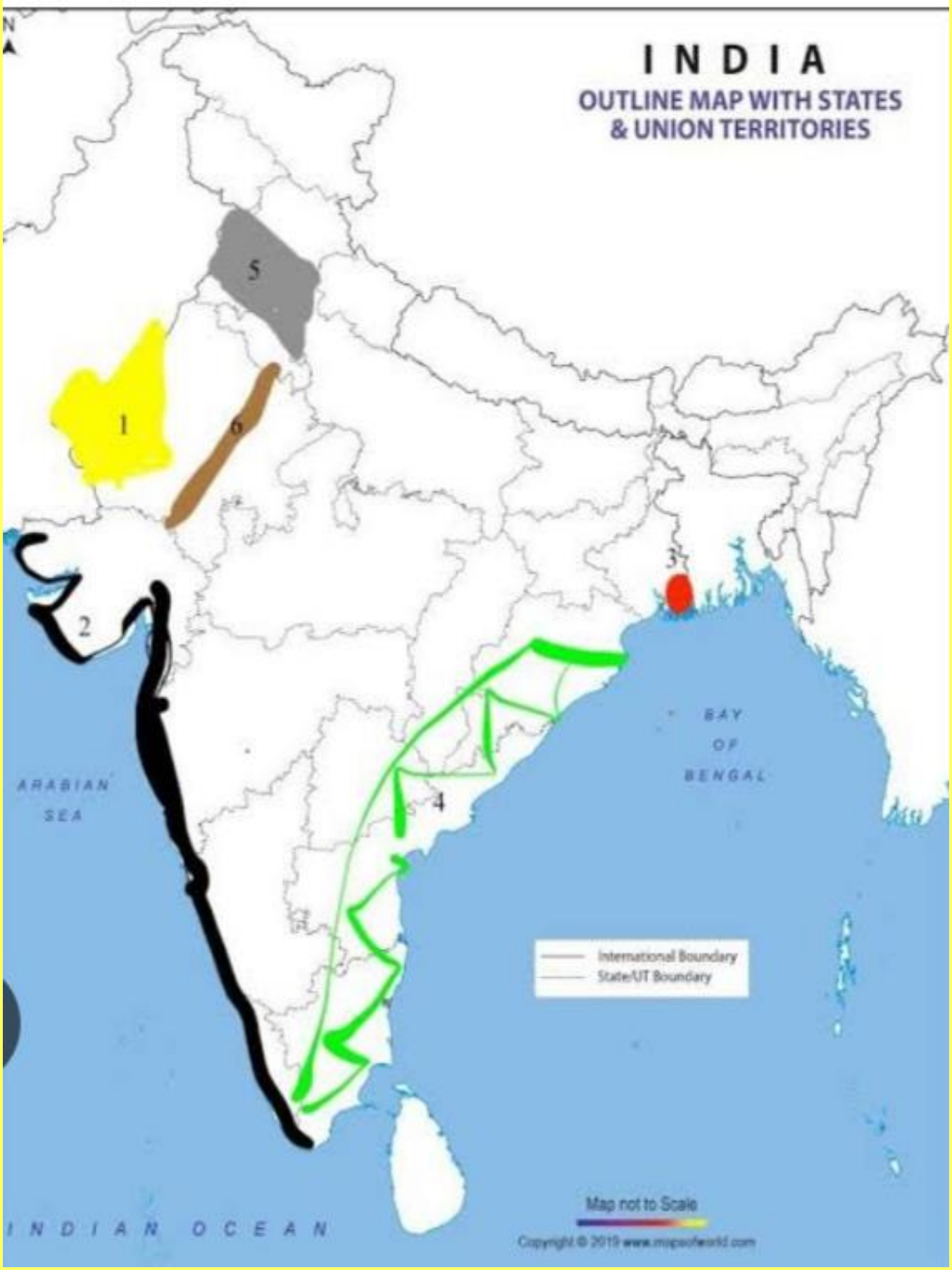
INDIA
OUTLINE MAP WITH STATES
& UNION TERRITORIES
1
2
3
4
5
6
ARABIAN
SEA
BAY
OF
BENGAL
INDIAN OCEAN
International Boundary
State/UT Boundary
Map not to Scale
Copyright © 2019 www.mapsofworld.com

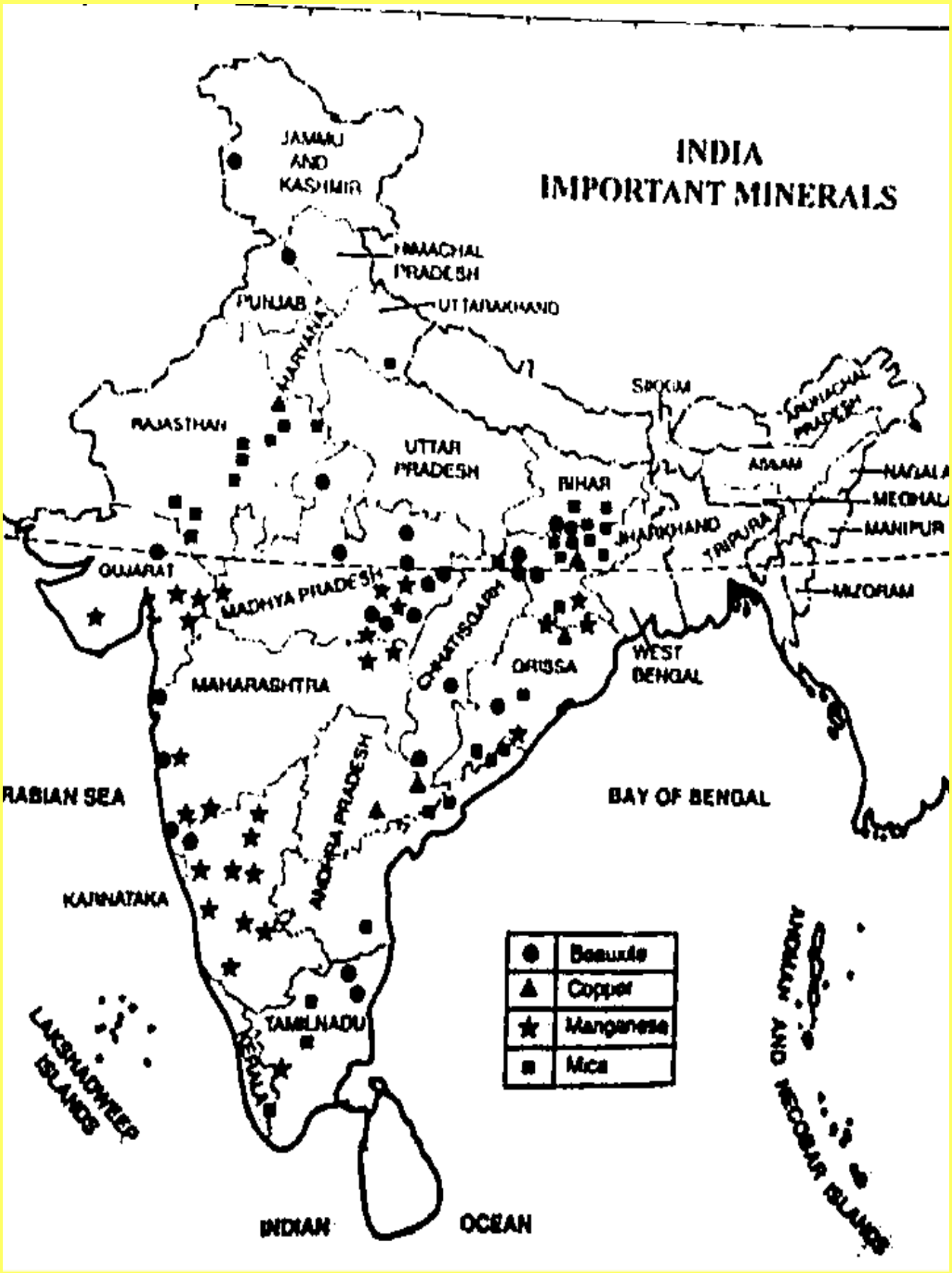
INDIA
IMPORTANT MINERALS
JAMMU AND KASHMIR
HIMACHAL PRADESH
PUNJAB
UTTARAKHAND
HARYANA
RAJASTHAN
UTTAR PRADESH
SIKKIM
ARUNACHAL PRADESH
ASSAM
NAGALAND
MEGHALAYA
MANIPUR
BIHAR
JHARKHAND
TRIPURA
MIZORAM
GUJARAT
MADHYA PRADESH
CHHATTISGARH
ORISSA
WEST BENGAL
MAHARASHTRA
ANDHRA PRADESH
ARABIAN SEA
BAY OF BENGAL
KARNATAKA
TAMILNADU
KERALA
LAKSHADWEEP ISLANDS
ANDAMAN AND NICOBAR ISLANDS
INDIAN OCEAN
Bauxite
Copper
Manganese
Mica

Sanskrit

लड्ग लकार प्रथम पुरुष मध्यम पुरुष उत्तम पुरुष के तीनों वचनों का वर्णन चित्र सहित संस्कृत की नोटबुक में कीजिए।
संस्कृत की नोटबुक में मुनि शब्द रूप लिखे और याद करें।
भू धातु रूप तीनों लकारों में लिखें
संस्कृत में समय से संबंधित नाम चित्र सहित लिखें
संस्कृत में किसी एक महापुरुष का चित्र बनाकर उसका वर्णन करें
कालिदास गार्गी का चित्र बनाएं और उनके बारे में कुछ शब्द लिखें।

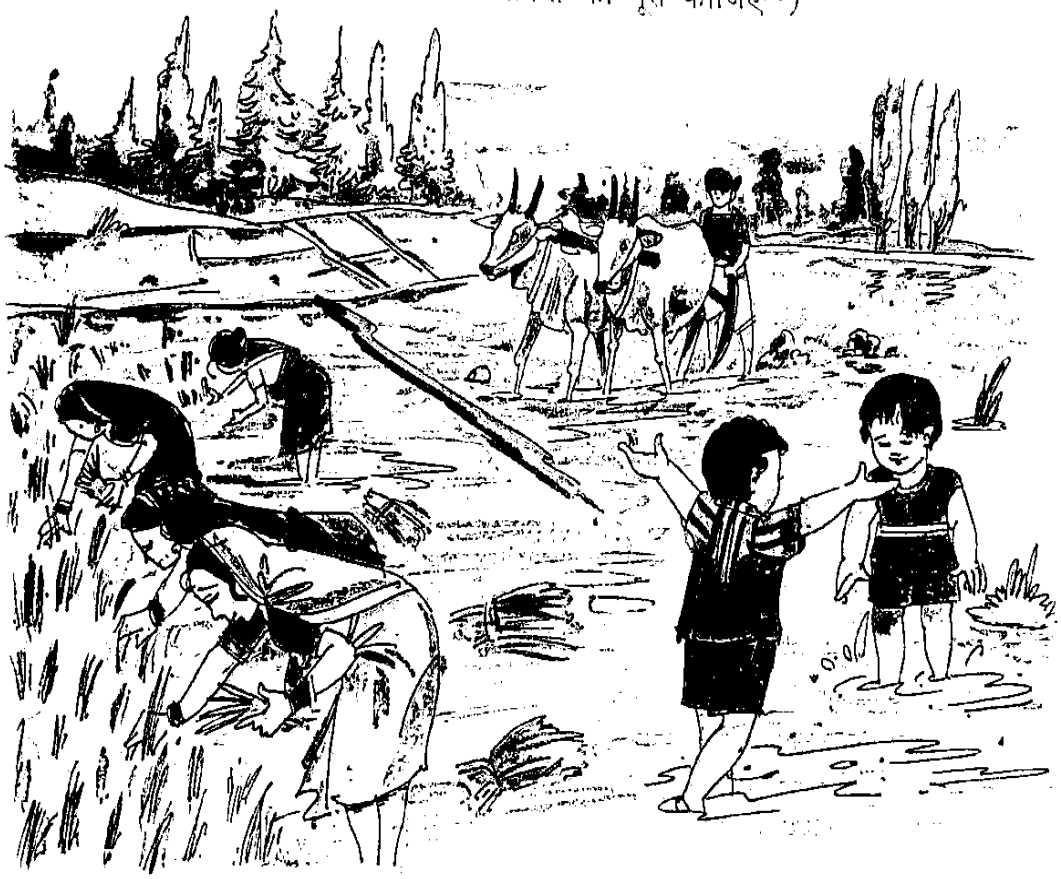

(चित्रं दृष्ट्वा मञ्जूषायां प्रदत्तैः शब्दैः वाक्यानि पूरयत–)

(चित्र को देखकर मंजूषा में दिए गए शब्दों से वाक्यों को पूरा कीजिए–)

मञ्जूषा क्रीडतः, क्षेत्रस्य, कर्षति, धान्यानि, महिलाः

(क) इदम् एकस्य ..... दृश्यम् अस्ति।

(ख) कृषकाः क्षेत्रे ..... वपन्ति

(ग) एकः कृषकः हलेन क्षेत्रं .....।

(घ) ..... धान्यानि रोपयन्ति।

(ङ) द्वौ बालकौ जले .....।

Punjabi

Activities

Section-A

1. ਨਾਂਵ ਦੀ ਪਰਿਭਾਸ਼ਾ ਲਿਖ ਕੇ ਇਸ ਦੀਆਂ ਕਿਸਮਾਂ ਦੇ ਨਾਮ ਲਿਖ ਕੇ ਇੱਕ ਕੋਲਾਜ ਤਿਆਰ ਕਰੋ ।

2. ਛੁੱਟੀਆਂ ਵਿੱਚ ਤੁਸੀਂ ਆਪਣੇ ਮਿੱਤਰ ਜਾਂ ਸਹੇਲੀ ਦੇ ਘਰ ਜਾਂਦੇ ਹੋ ਉਥੇ ਉਸ ਦੇ ਮਾਤਾ ਜੀ ਨਾਲ ਮਿਲਦੇ ਹੋ ਓਹਨਾਂ ਦੀਆ ਕਿਹੜੀਆ

   ਆਦਤਾਂ ਨੇ ਤੁਹਾਨੂੰ ਪ੍ਰਭਾਵਿਤ ਕੀਤਾ ਹੈ । A4sheet ਤੇ ਇਕ ਸੂਚੀ ਬਣਾਉ।

1. ਲਗਾ ਮਾਤਰਾਵਾਂ ਦਾ ਇੱਕ ਚਾਰਟ ਤਿਆਰ ਕਰੋ।

2. ਵੱਖ-ਵੱਖ ਖੇਡਾਂ ਦੇ ਕੁਝ ਪ੍ਰਸਿੱਧ ਖਿਡਾਰੀਆਂ ਦੀਆਂ ਤਸਵੀਰਾਂ ਲਗਾ ਕੇ ਉਹਨਾਂ ਦੇ ਨਾਮ ਲਿਖ ਕੇ ਇੱਕ ਕੋਲਾਜ ਤਿਆਰ ਕਰੋ।

ਦੋਹਰਾਈ ਦਾ ਕੰਮ :-

ਪਾਠ – ਪੁਸਤਕ -

ਪਾਠ-1 ਆ ਨੀ ਤਿਤਲੀਏ, ਪਾਠ-2 ਮਮਤਾ ਦੀ ਮੂਰਤ , ਪਾਠ-3 ਚੰਗੀਆ ਆਦਤਾਂ ਅਪਣਾਓ, ਪਾਠ-4 ਖਿਡੌਣਿਆਂ ਵਾਲੀ ਦੁਕਾਨ, ਪਾਠ-5 ਬਾਜ ਅਤੇ ਕਾਂ

ਵਿਆਕਰਨ:- ਪਾਠ-1 ਭਾਸ਼ਾ ਜਾਂ ਬੋਲੀ, ਪਾਠ-2 ਵਿਆਕਰਨ, ਪਾਠ-3 ਵਰਨ-ਬੋਧ ਪਾਠ-4 ਲਿਪੀ ਅਤੇ ਵਰਨਮਾਲਾ, ਪਾਠ-5ਲਗਾਂ ਅਤੇ ਲਗਾਖਰ

Computer Science

1. Learn chapter 1 Computer network
2. Learn chapter 2 Access Creating a Database
3. Learn chapter 3 Access tables and forms
4. Read chapter 4
5. Write the steps
   a) How to sort the data in Ms access
   b) How to find replace the data in ms access.
6. Make a Chart on computer network.

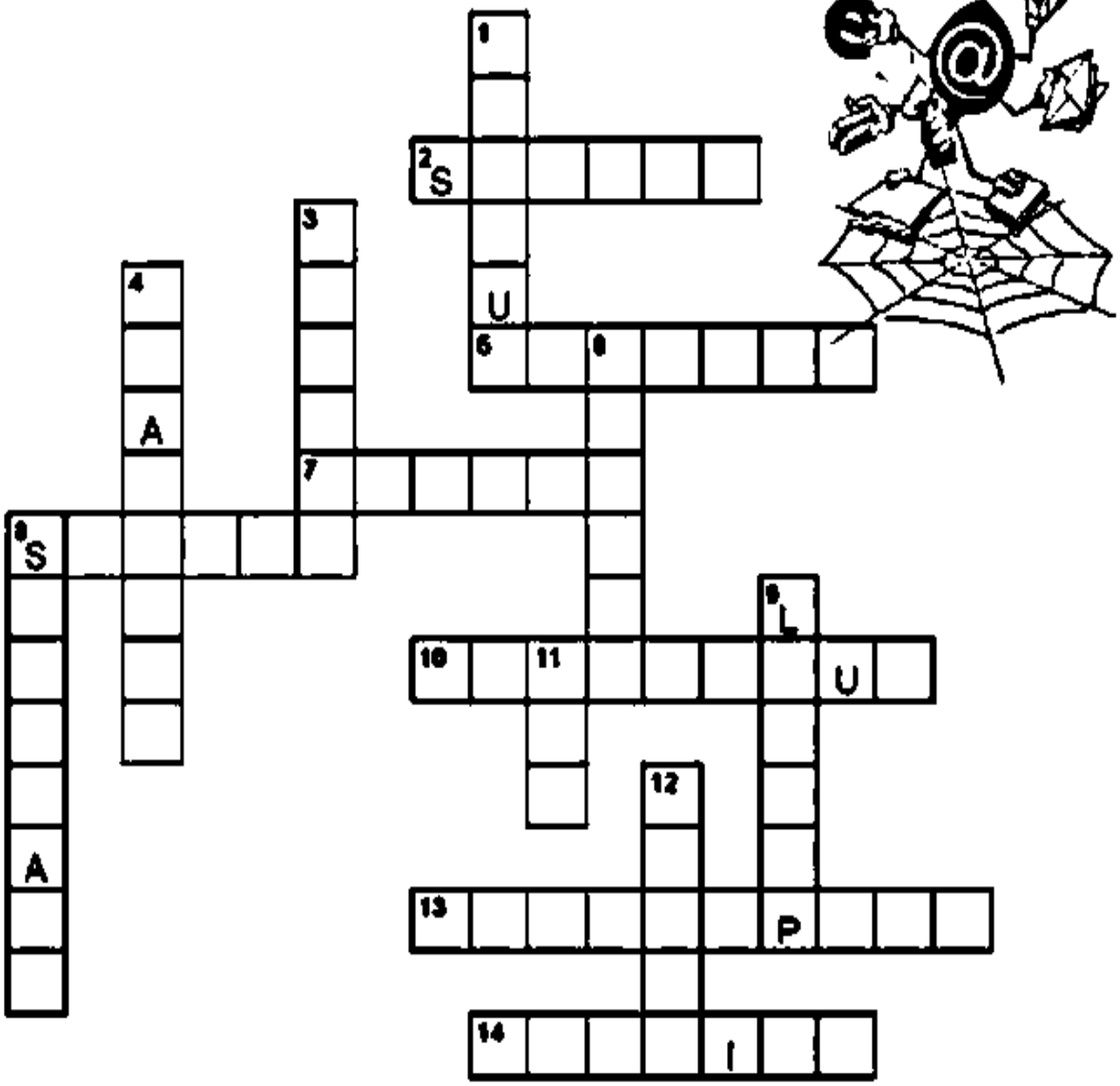

Using the Across and Down clues, write the correct words in the numbered grid below.

ACROSS

2. the part of the computer that you look at
5. instructions for a computer to follow
7. a type of communications systems that sends messages via internet
8. person who is always using and constantly online
10. a person who uses the Internet
13. the imaginary place where electronic messages, etc. exist while they are being sent between computers

DOWN

1. (making a) copy of a file, program, etc.
3. a person who secretly finds a way of looking at and /or changing information on somebody else's computer without permission
4. an area on the Internet where people can communicate with each other
6. on the Internet
8. computer programs
9. a portable personal computer

Enjoy your holidays and have fun.